Lesson 15: The Nearest Multiples of 1,000, 10,000, and 100,000

- Let's find multiples of 1 thousand, 10 thousand, and 100 thousand that are the nearest to a number.

Warm-up: Estimation Exploration: What Could It Be?

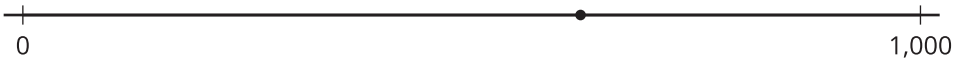

What number could this point represent?

Record an estimate that is:

too low	about right	too high

CC BY 2021 Illustrative Mathematics®

15.1: Closer to This or That?

1. Answer each question. Use the number lines if they are helpful.

   a.

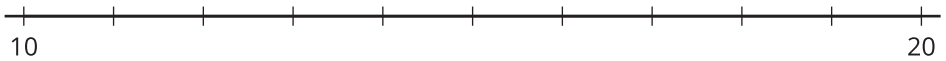

Is 16 closer to 10 or to 20?

   b.

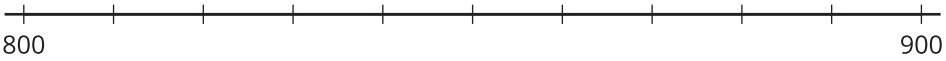

Is 816 closer to 800 or to 900?

   c.

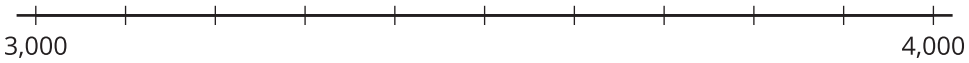

Is 3,816 closer to 3,000 or 4,000?

   d.

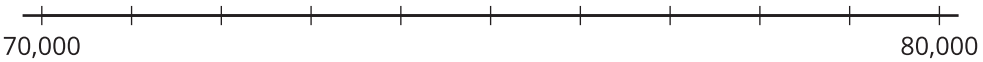

Is 73,816 closer to 70,000 or 80,000?

   e.

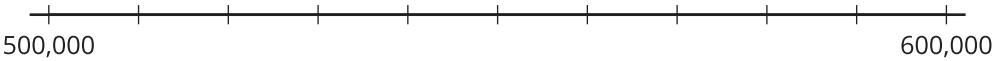

Is 573,816 closer to 500,000 or 600,000?

CC BY 2021 Illustrative Mathematics®

2. For 816:
   - The nearest multiple of 1,000 is 1,000.
   - The nearest multiple of 100 is 800.
   - The nearest multiple of 10 is 820.

   Complete the table with the nearest multiple of 10, 100, 1,000, 10,000, and 100,000 for each number.

nearest multiple of ...	10	100	1,000	10,000	100,000
16		--	--	--	--
816	820	800	1,000	--	--
3,816				--	--
73,816					
573,816					

CC BY 2021 Illustrative Mathematics®

15.2: Closer to Which Number?

1. Answer each question. Label and use the number lines if they are helpful.

   a.

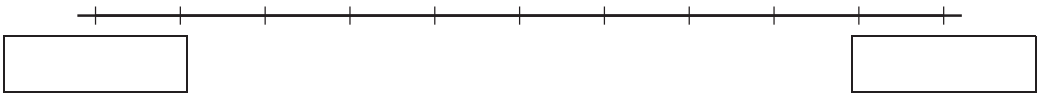

Is 425,193 closer to 400,000 or 500,000?

   b.

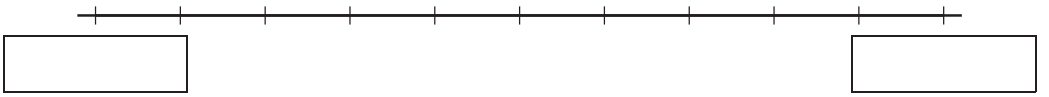

Is 425,193 closer to 420,000 or 430,000?

   c.

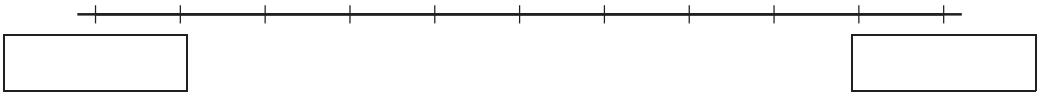

Is 425,193 closer to 425,000 or 426,000?

   d.

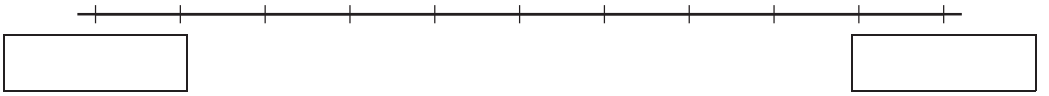

Is 425,193 closer to 425,100 or to 425,200?

   e.

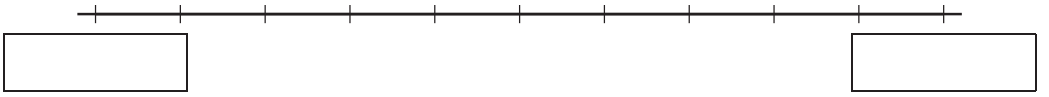

Is 425,193 closer to 425,190 or to 425,200?

CC BY 2021 Illustrative Mathematics®

2. For the number 425,193:

- The nearest multiple of 100,000 is _____.
- The nearest multiple of 10,000 is _____.
- The nearest multiple of 1,000 is _____.
- The nearest multiple of 100 is _____.
- The nearest multiple of 10 is _____.

CC BY 2021 Illustrative Mathematics®

15.3: What's the Nearest Multiple?

1.

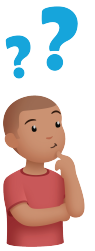

For the number 136,850, Han can name the nearest multiple of 100,000, 10,000, and 1,000.

   He is stuck when trying to name the nearest multiple of 100.

nearest multiple of . . .	100,000	10,000	1,000
136,850			

   a. In the table, write the nearest multiples that Han knows for each place value. Use number lines if they are helpful.

   b. Why might it be tricky to name the nearest multiple of 100 for 136,850? What do you think it is?

2. Name the nearest multiples of 100,000, 10,000, 1,000, and 100 for each number.

nearest multiple of . . .	100,000	10,000	1,000	100
191,530				
70,500				

CC BY 2021 Illustrative Mathematics®