Lesson 5: Some Triangles, All Triangles

- Let's explore what makes a shape a triangle.

Warm-up: Which One Doesn't Belong: Shapes

Which one doesn't belong?

A

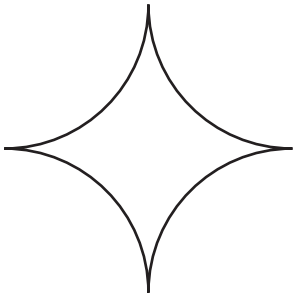

B

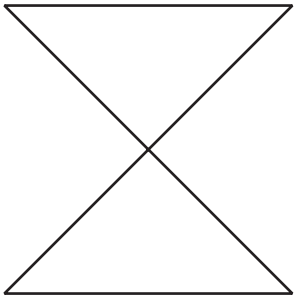

C

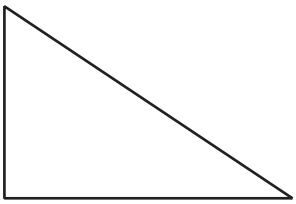

D

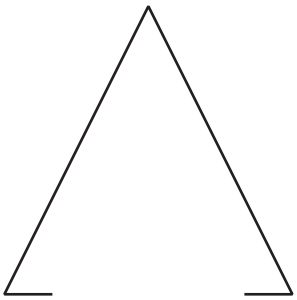

CC BY 2021 Illustrative Mathematics®

5.1: Triangles and “Not Triangles”

1.

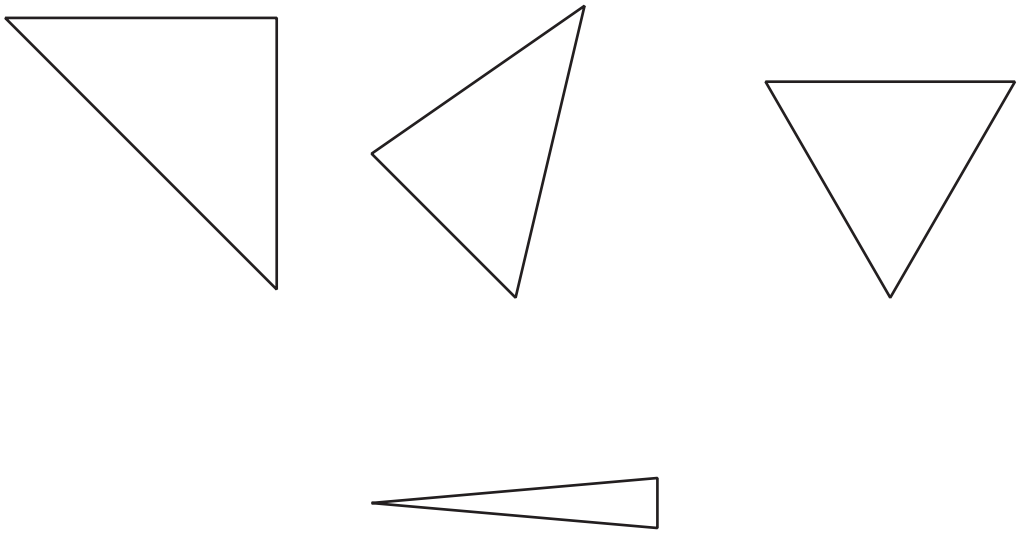

These are triangles.

What is the same about all these triangles?

CC BY 2021 Illustrative Mathematics®

2.

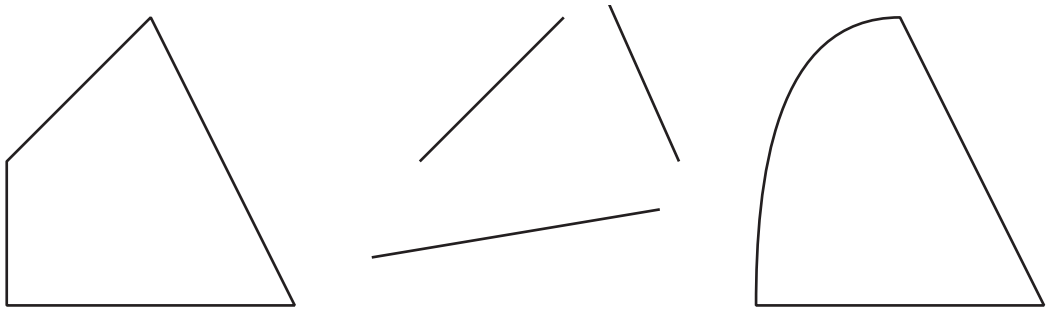

These are not triangles.

What makes these shapes different from the triangles?

CC BY 2021 Illustrative Mathematics®

5.2: Draw Triangles

1.

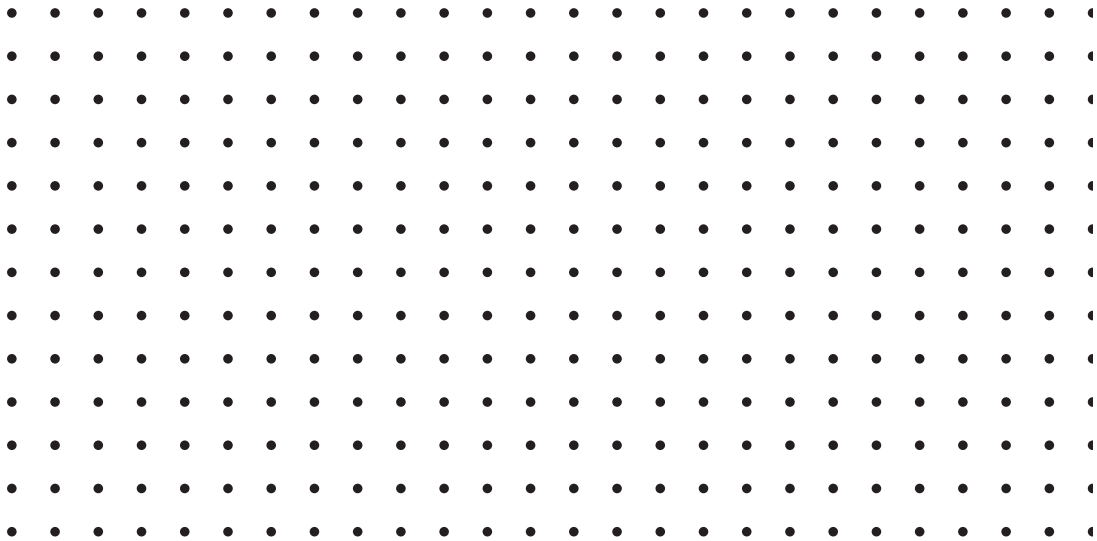

Draw 3 different triangles.

2.

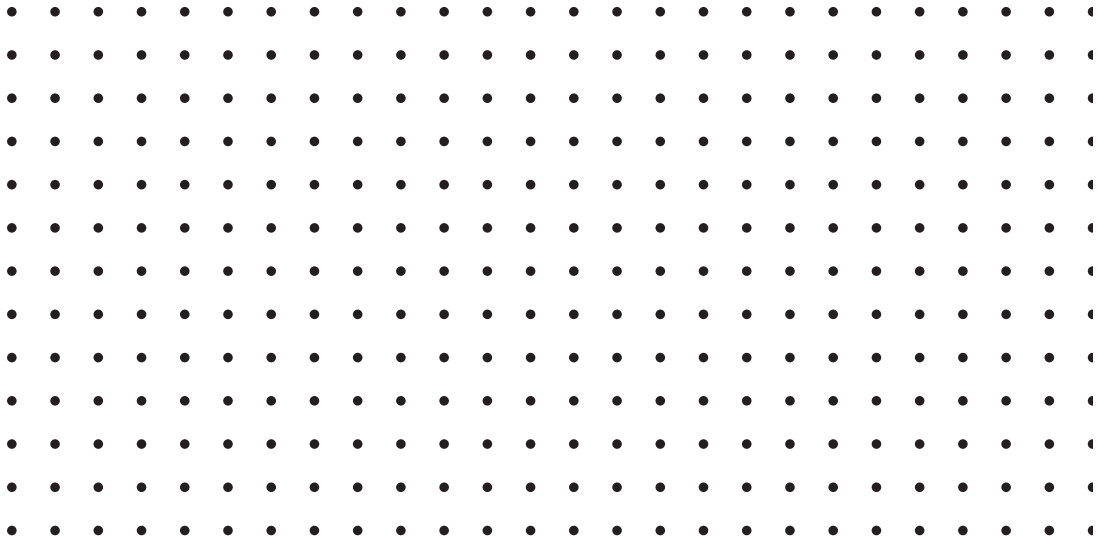

Draw 3 different shapes that are not triangles.

CC BY 2021 Illustrative Mathematics®

5.3: Centers: Choice Time

Choose a center.

Geoblocks

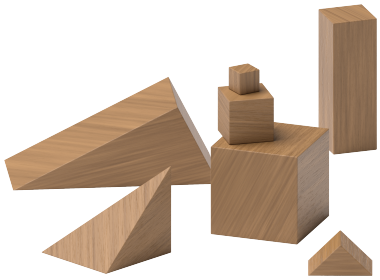

How Are They the Same?

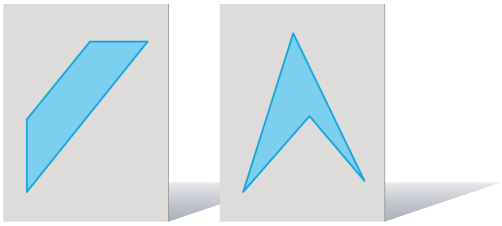

Compare

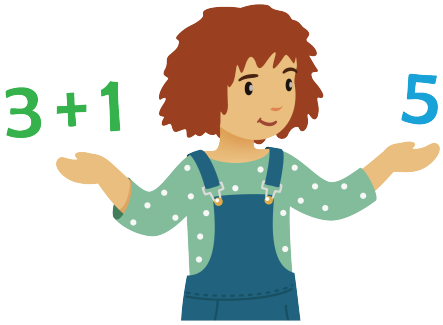

How Close?

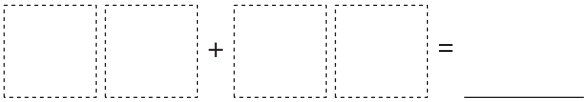

CC BY 2021 Illustrative Mathematics®