Grade 1 Unit 3
Lesson 24
CC BY 2021 Illustrative Mathematics®

Unit 3 Lesson 24: Relate Counting to Addition and Subtraction

WU Choral Count: Backward from 50 (Warm up)

Student Task Statement

1 Different Ways to Subtract

Student Task Statement

Yesterday, we saw Diego's method to find the value of $15 - 8$.

Diego's way

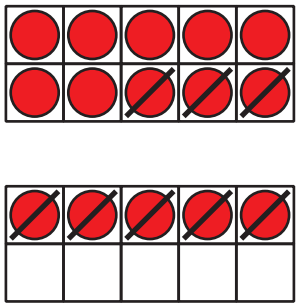

Tyler's way

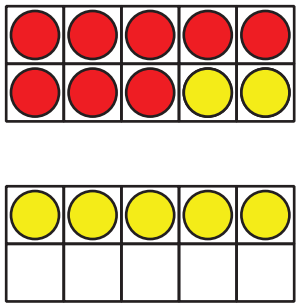

Find the value of each difference using Diego's way, then using Tyler's way.

Diego's Way

Tyler's Way

1. $16 - 3$

Diego's Way

Tyler's Way

2. $17 - 8$
3. $18 - 15$

2 Find the Number That Makes Each Equation True

Student Task Statement

Find the number that makes each equation true.
Be sure you can explain your thinking in a way that others will understand.

Set A:

1. $12 - 7 = \square$
2. $18 - 5 = \square$
3. $\square = 14 - 6$
4. $15 - 12 = \square$
5. $13 - 4 = \square$

Set B:

1. $5 + \square = 18$
2. $13 = \square + 6$
3. $20 = 15 + \square$