Lesson 10: One of the Pieces, All of the Pieces

- Let's describe equal pieces of shapes.

Warm-up: Which One Doesn't Belong: Split Shapes

Which one doesn't belong?

A

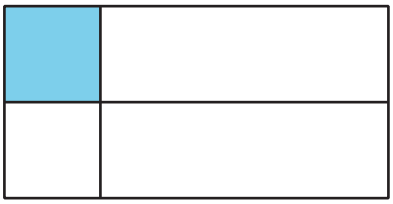

B

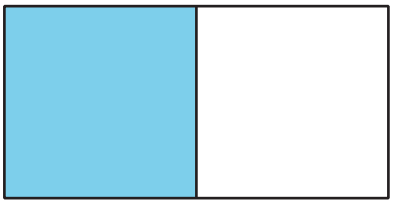

C

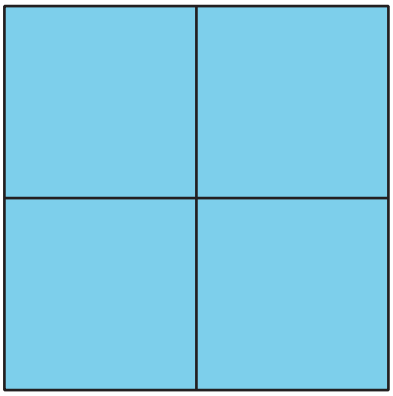

D

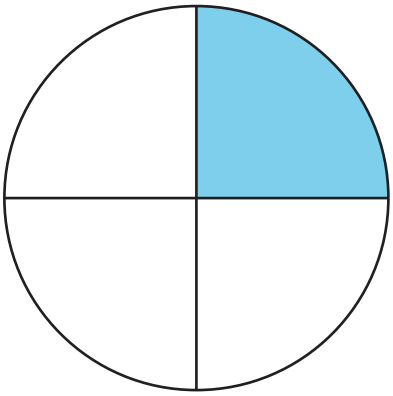

CC BY 2021 Illustrative Mathematics®

10.1: Color a Piece

1.

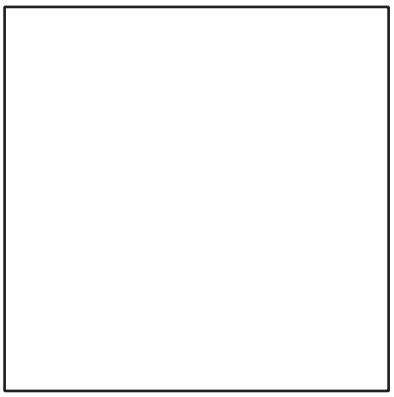

Split the square into halves.

Color in one of the halves.
How much of the square is colored in?

_____

2.

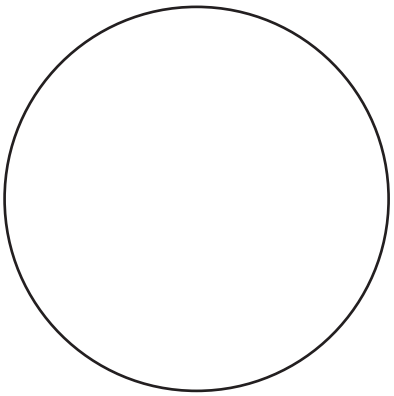

Split the circle into fourths.

Color in one of the fourths.
How much of the circle is colored in?

_____

CC BY 2021 Illustrative Mathematics®

10.2: Card Sort: Shaded Pieces

1.

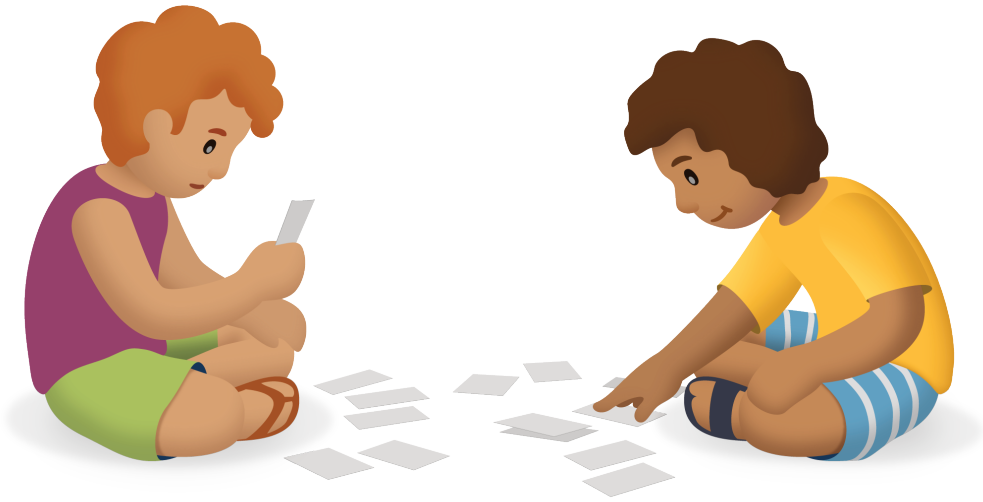

Sort the cards into categories in a way that makes sense to you. Explain how you sorted the cards.

CC BY 2021 Illustrative Mathematics®

2. Sort your cards into these categories.
   Write the letter of each card in the space for its category.

A fourth or quarter is shaded	A half is shaded

CC BY 2021 Illustrative Mathematics®

The whole shape is shaded	Not equal pieces

CC BY 2021 Illustrative Mathematics®

10.3: Describe Equal Pieces

Here are some ways to describe the shapes.

- split into fourths
- split into halves
- split into quarters

- a half shaded
- a quarter shaded
- a fourth shaded
- two of the halves shaded
- four of the fourths shaded

Label each shape with at least one phrase from the lists.

1.

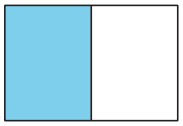

_____

2.

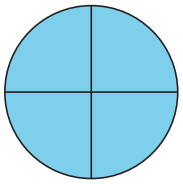

_____

3.

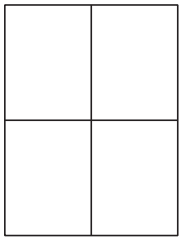

_____

CC BY 2021 Illustrative Mathematics®

4.

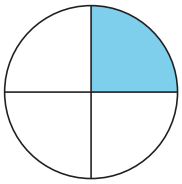

_____

5.

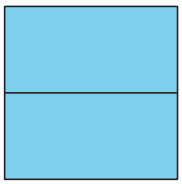

_____

6.

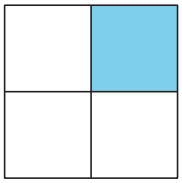

_____

7.

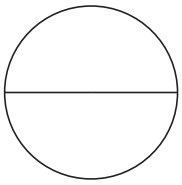

_____

CC BY 2021 Illustrative Mathematics®