Lesson 15: Write Times

- Let's write times in hours and half hours.

Warm-up: True or False: Close To 30

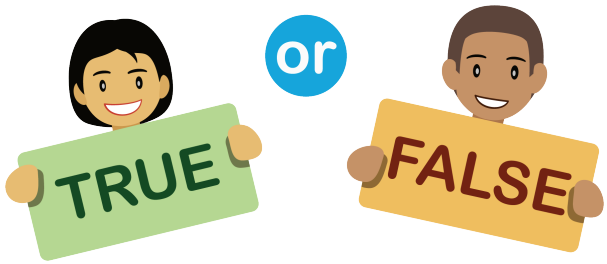

Decide if each statement is true or false.

Be prepared to explain your reasoning.

- $30 = 30$

- $10 + 15 = 15 + 10$

- $10 + 10 + 10 = 3$

CC BY 2021 Illustrative Mathematics®

15.1:

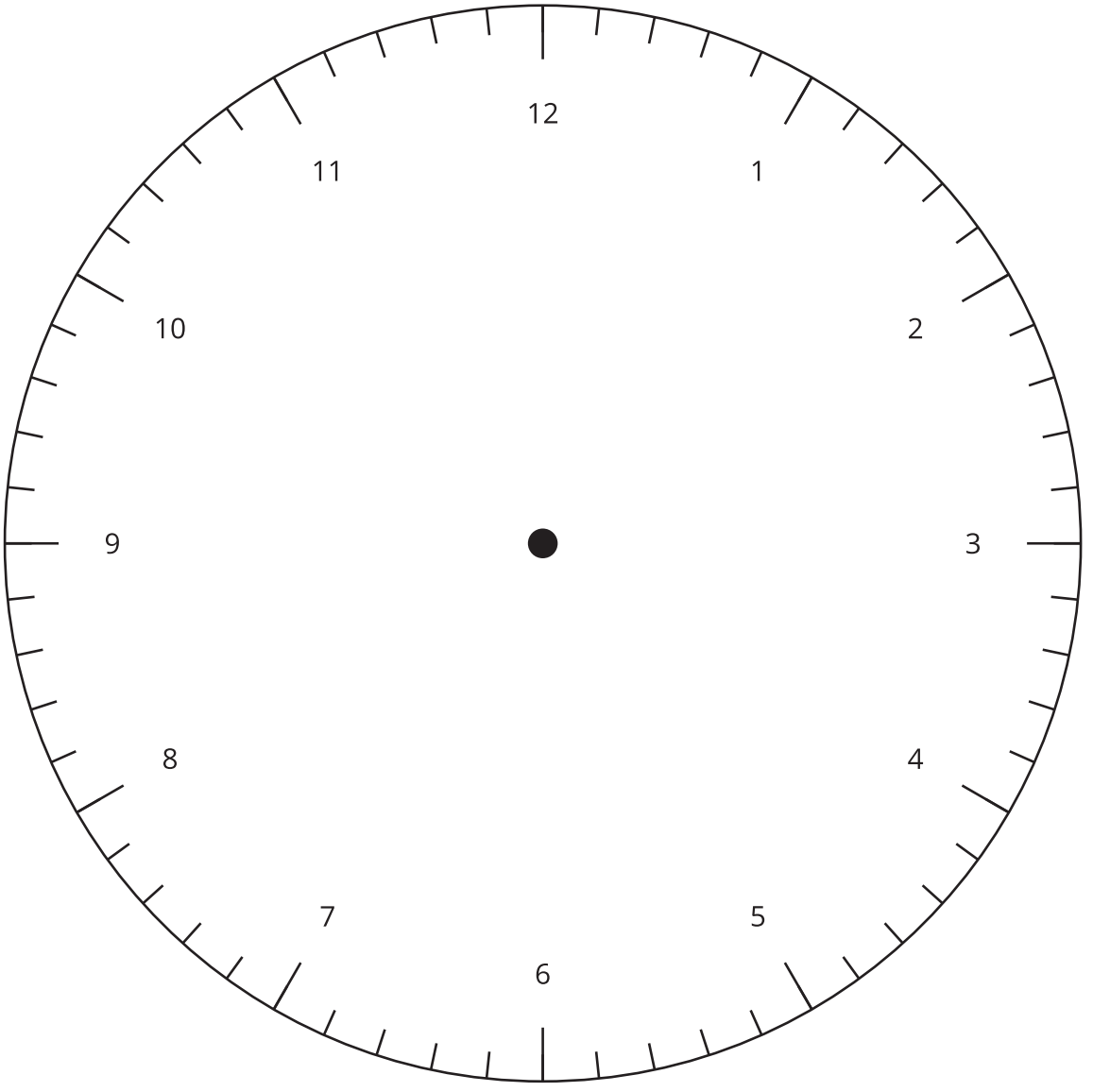

Count the Minutes

Start at 12.

Count the minutes around the clock until you get to half the clock.

Circle where you stop.

CC BY 2021 Illustrative Mathematics®

Synthesis:

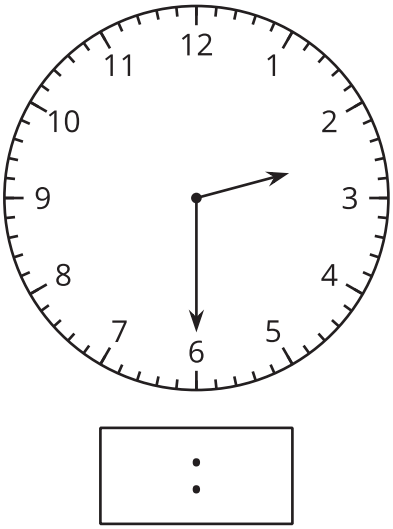

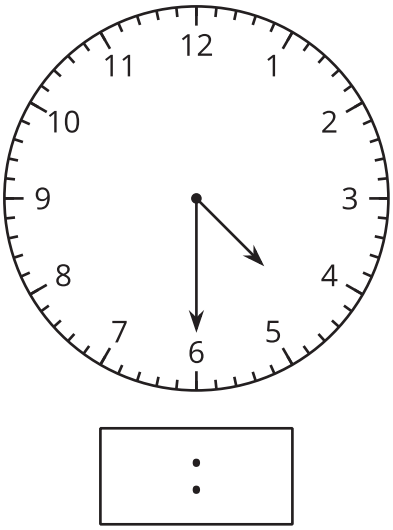

CC BY 2021 Illustrative Mathematics®

15.2: All the Time in the World

1. For each clock, write the time.

   a.

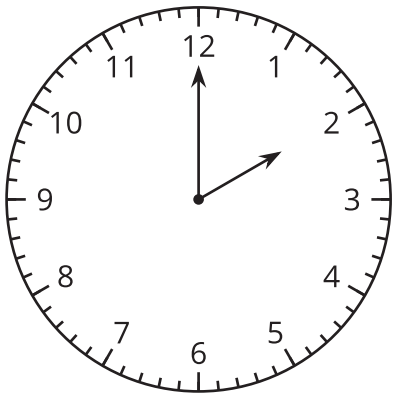

   :

   b.

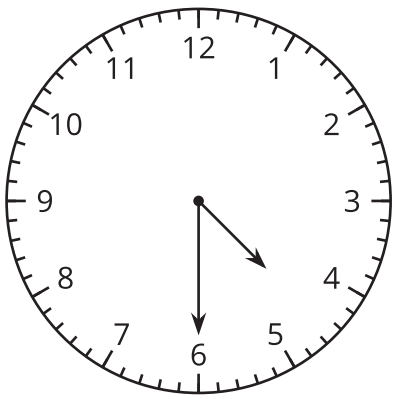

   :

CC BY 2021 Illustrative Mathematics®

c.

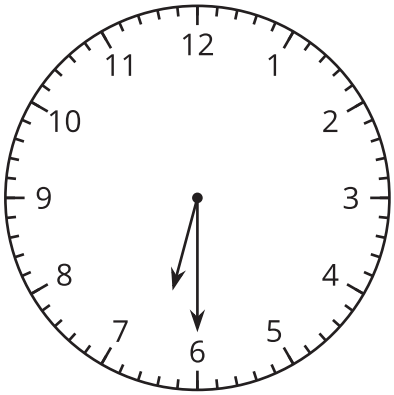

:

d.

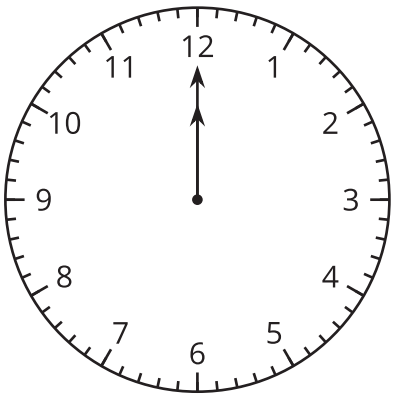

:

CC BY 2021 Illustrative Mathematics®

e.

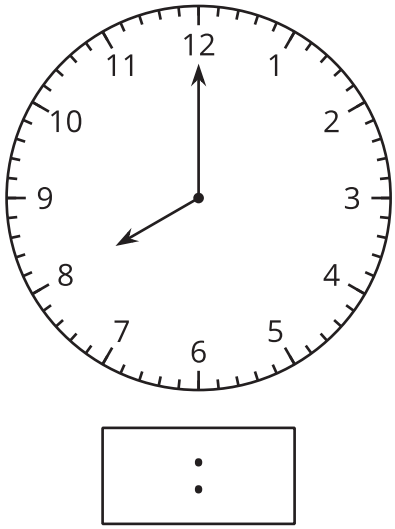

2. For each clock, draw the minute hand and write the time.

a.

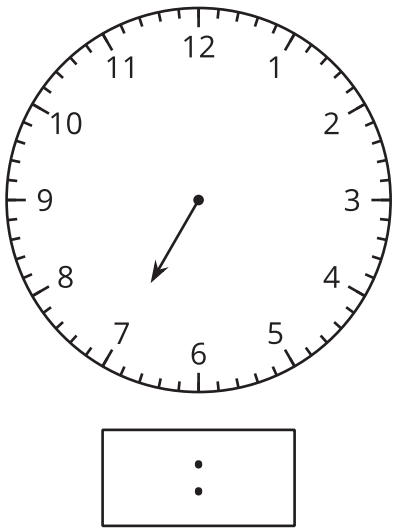

CC BY 2021 Illustrative Mathematics®

b.

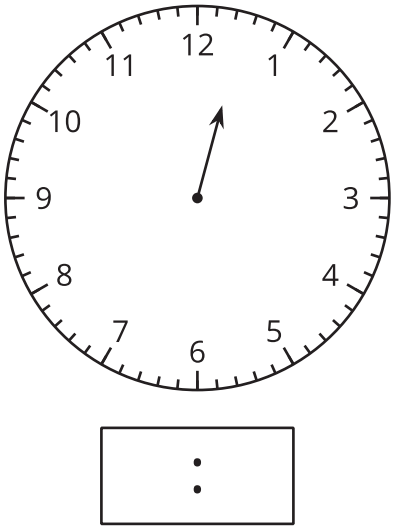

c.

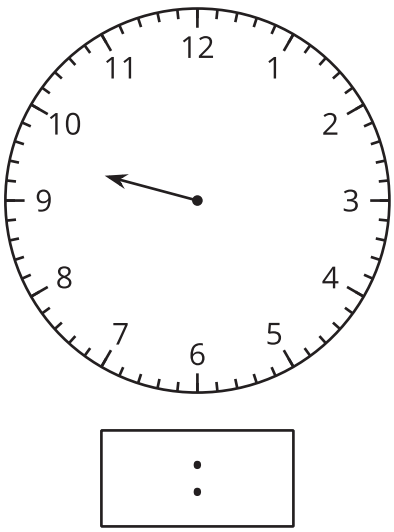

CC BY 2021 Illustrative Mathematics®

d.

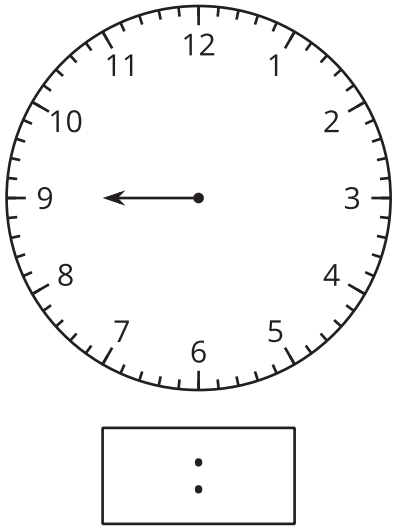

e.

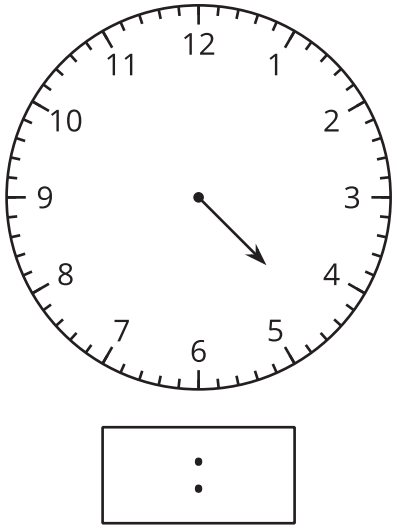

CC BY 2021 Illustrative Mathematics®

3.

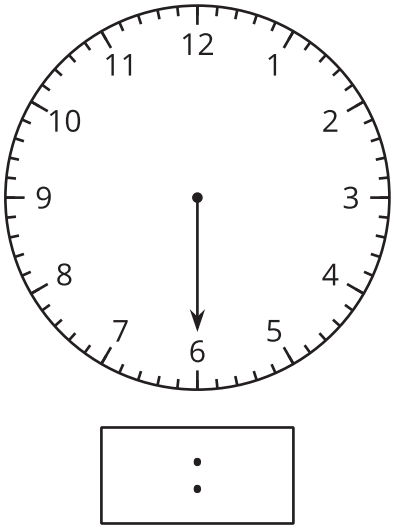

This clock only has a minute hand.
   What time could it be?
   Draw an hour hand and write the time.

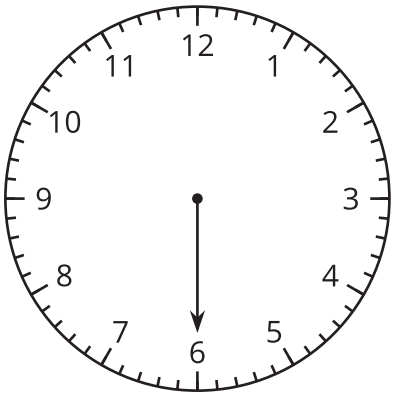

If you have time: What other times can you show on the clock?

CC BY 2021 Illustrative Mathematics®