Lesson 16: Hard Times

- Let's show time in hours and half-hours.

Warm-up: Number Talk: Tens and Ones

Find the value of each expression mentally.

- $8 + 32$
- $8 + 33$
- $8 + 38$
- $8 + 48$

CC BY 2021 Illustrative Mathematics®

16.2: What's the Time, Again?

1.

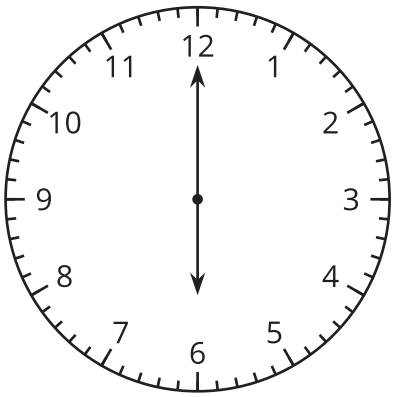

Diego says this clock shows 6:00.

Priya says the clock shows 12:30.

Who do you agree with? Why?

CC BY 2021 Illustrative Mathematics®

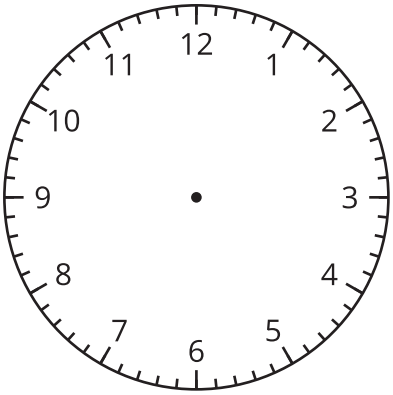

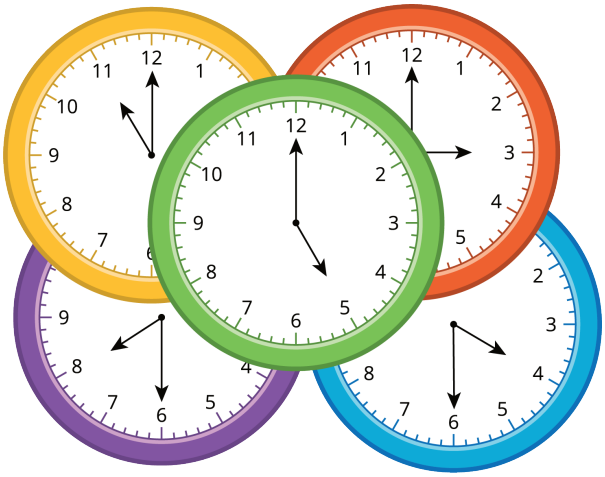

Synthesis:

CC BY 2021 Illustrative Mathematics®

16.3: Sunday Schedule

Fill in the blanks to show your ideal Sunday schedule.

Time	Activity	Clock
:	_____	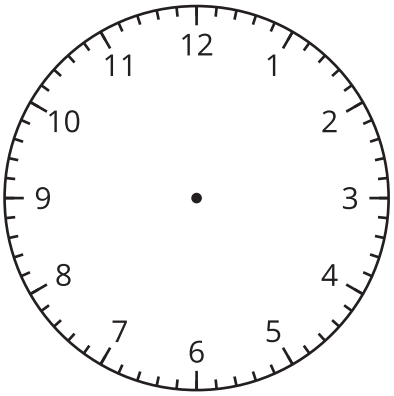
:	_____	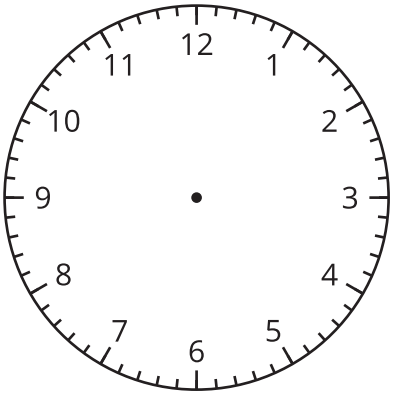
:	_____	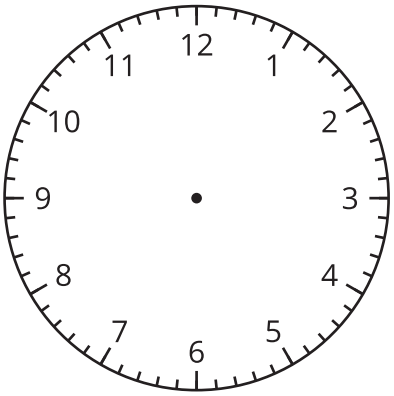

CC BY 2021 Illustrative Mathematics®

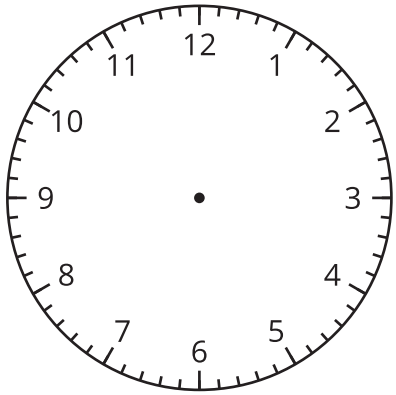

:

_____

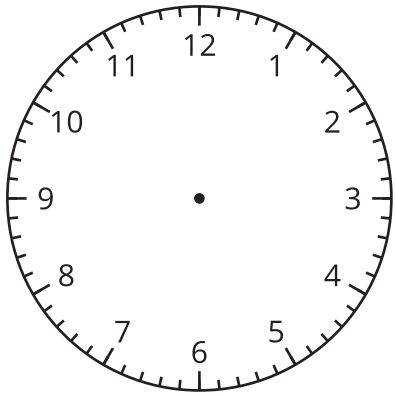

:

_____

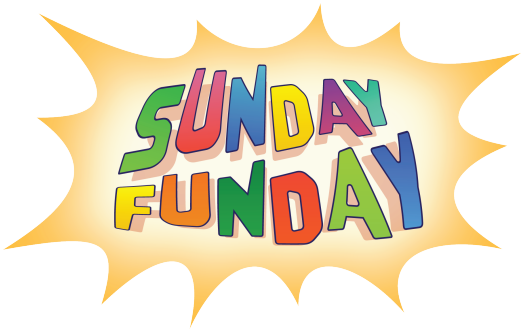

CC BY 2021 Illustrative Mathematics®

Section Summary

Section Summary
We learned how to tell time to the hour and half hour.

We learned when the minute hand points to the 12, the hour hand points to a number. We say "___ o'clock."

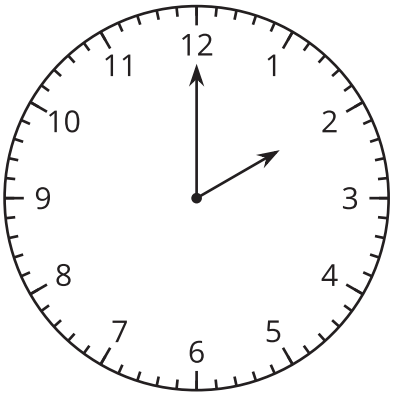

It is 2 o'clock.

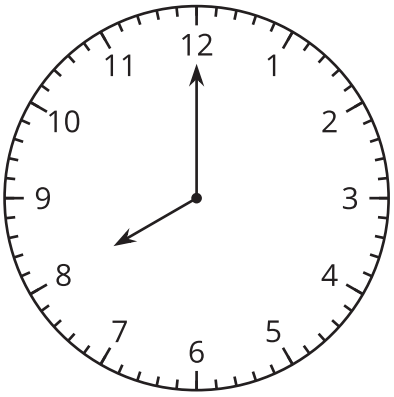

It is 8 o'clock.

We learned when the minute hand has gone half way around the clock and points to the 6, the hour hand points halfway between 2 numbers. We say "half past ___."

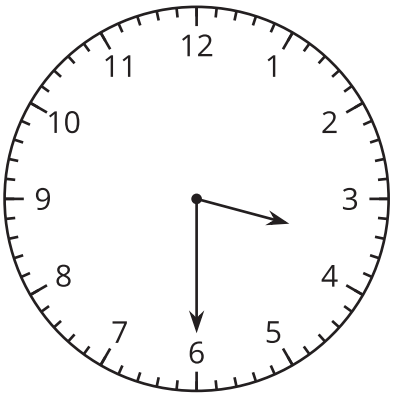

It is half past 3.

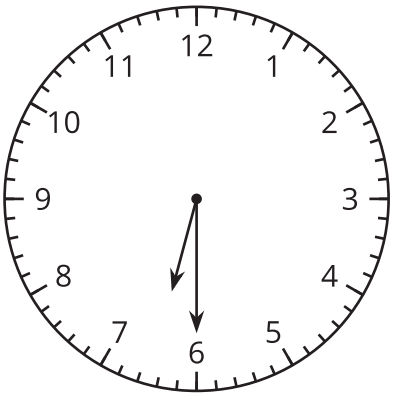

It is half past 6.

CC BY 2021 Illustrative Mathematics®

We learned how to write time.

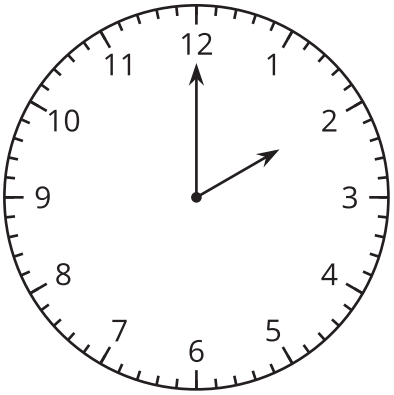

It is 2:00.

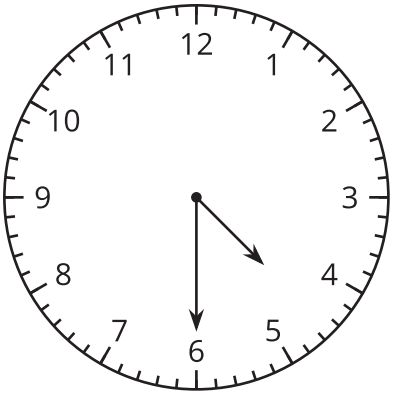

It is 4:30.

CC BY 2021 Illustrative Mathematics®