Lesson 1: Compare, Count on, and Count Back

- Let's compare numbers and add or subtract.

Warm-up: Number Talk: Count Back

Find the value of each expression mentally.

- $586 - 6$
- $586 - 8$
- $434 - 5$
- $352 - 4$

CC BY 2021 Illustrative Mathematics®

1.1: Notice the Difference

Tyler and Elena were asked to find the value of $81 - 79$.
Their work is shown.

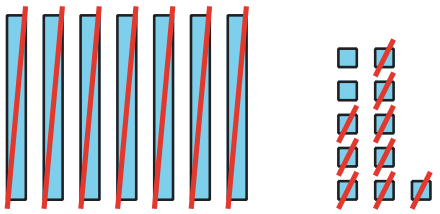

Tyler

$$81 - 70 = 11$$
$$11 - 9 = 2$$

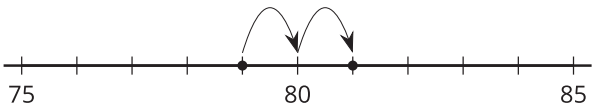

Elena

$$81 - 79 = 2$$

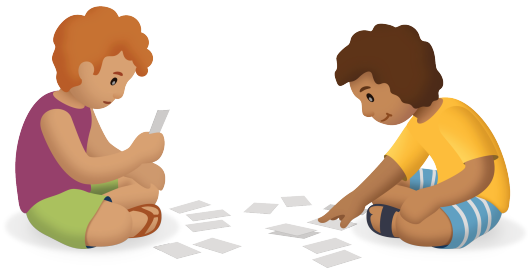

What do you notice? What do you wonder?

CC BY 2021 Illustrative Mathematics®

1.

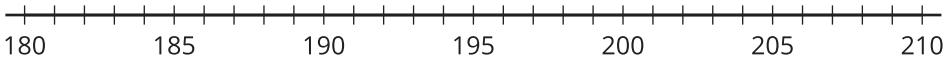

Locate and label 203 and 198 on the number line.

Compare using >, <, or =.

_____ ☐ _____

Find the value of $203 - 198$. Show your thinking.

CC BY 2021 Illustrative Mathematics®

2.

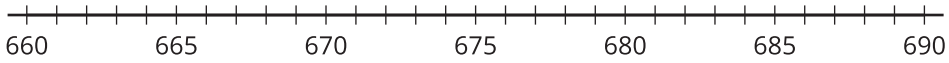

Locate and label 673 and 680 on the number line.

Compare using >, <, or =.

_____ $\square$ _____

Find the value of $680 - 673$. Show your thinking.

CC BY 2021 Illustrative Mathematics®

3.

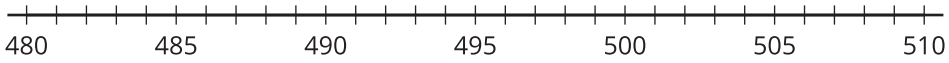

Locate and label 501 and 499 on the number line.

Find the value of $501 - 499$. Show your thinking.

4. Find the value of $400 - 396$. Show your thinking.

CC BY 2021 Illustrative Mathematics®

1.2:

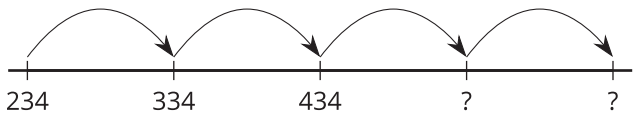

What's the Big Difference?

1.

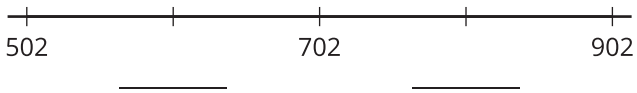

Fill in the missing numbers.

Does this number line show counting on by 10 or counting on by 100?

_____

2.

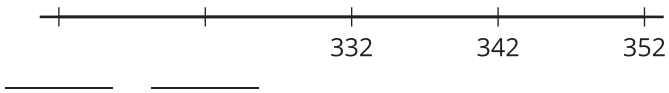

Fill in the missing numbers.

Does this number line show counting on by 10 or counting on by 100?

_____

CC BY 2021 Illustrative Mathematics®

3.

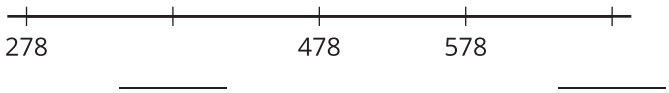

Fill in the missing numbers.

Does this number line show counting on by 10 or counting on by 100?

_____

4. Fill in the missing numbers to show counting on by 10.

739, 749, _____, 769, _____

5. Explain how you can tell your numbers show counting on by 10 and not counting on by 100.

_____

_____

_____

CC BY 2021 Illustrative Mathematics®