Lesson 3: Count on or Count Back to Subtract

- Let's find the difference between numbers.

Warm-up: Number Talk: Tens and Hundreds

Find the value of each expression mentally.

- $120 + 20$
- $120 + 200$
- $124 + 30$
- $124 + 300$

CC BY 2021 Illustrative Mathematics®

3.1: Jump Back, Back, Back

Jada and Andre found the value of $375 - 24$.

Here is their work.

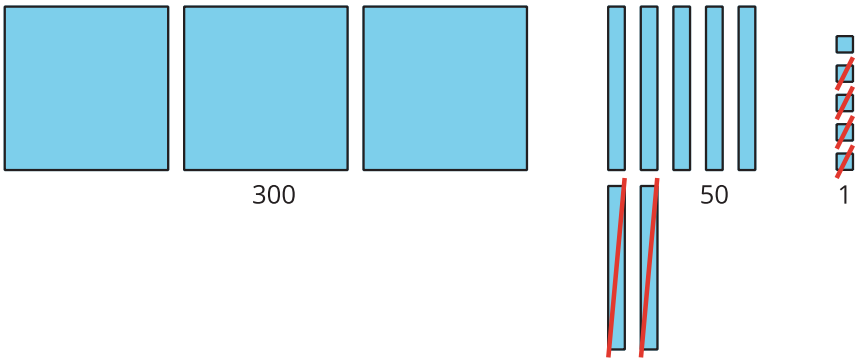

Jada's Work

$375 - 24 = 351$

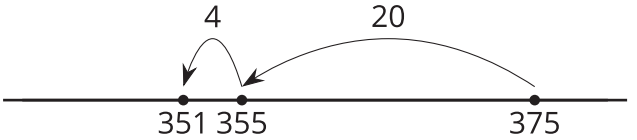

Andre's Work

$375 - 20 = 355$
$355 - 4 = 351$
$375 - 24 = 351$

What do you notice? What do you wonder?

CC BY 2021 Illustrative Mathematics®

1. Try Andre's way to find the value of $189 - 73$.

   Show your thinking. Use a number line if it helps.

2. Find the value of $647 - 46$ in your own way.

   Show your thinking. Use a number line if it helps.

CC BY 2021 Illustrative Mathematics®

3.2:

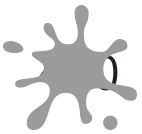

Who Spilled Paint?

Oh no! Diego spilled paint on his paper and now he can't see all the numbers. Find the number hidden by the paint.

+ 540 = 1,000

Find the number that makes each equation true.

1. 250 + 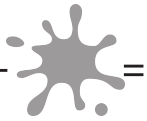 = 1,000
2. 600 – 440 = 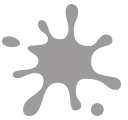
3. 680 + 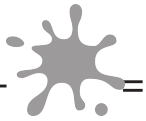 = 900
4. 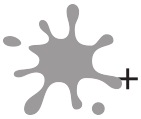 + 590 = 1,000
5. 900 – 370 = 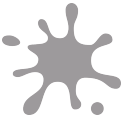

1. _____
2. _____
3. _____
4. _____
5. _____

CC BY 2021 Illustrative Mathematics®