# Lesson 15 Practice Problems

1. Solve: $\begin{cases} y = 6x \\ 4x + y = 7 \end{cases}$

2. Solve: $\begin{cases} y = 3x \\ x = -2y + 70 \end{cases}$

3. Which equation, together with $y = -1.5x + 3$, makes a system with one solution?

   A. $y = -1.5x + 6$

   B. $y = -1.5x$

   C. $2y = -3x + 6$

   D. $2y + 3x = 6$

   E. $y = -2x + 3$

4. The system $x - 6y = 4$, $3x - 18y = 4$ has no solution.

   a. Change one constant or coefficient to make a new system with one solution.

   b. Change one constant or coefficient to make a new system with an infinite number of solutions.


CC BY Open Up Resources. Adaptations CC BY IM.

5.

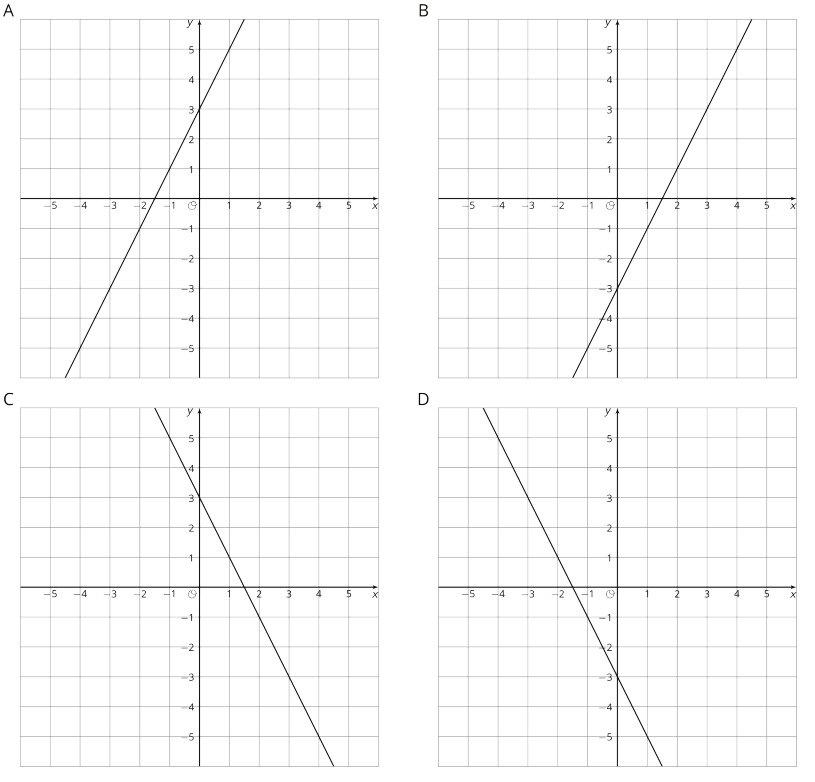

Match each graph to its equation.

a. $y = 2x + 3$

b. $y = -2x + 3$

c. $y = 2x - 3$

d. $y = -2x - 3$

(From Unit 5, Lesson 9.)

6. Here are two points: $(-3, 4)$, $(1, 7)$. What is the slope of the line between them?

A. $\frac{4}{3}$

B. $\frac{3}{4}$

C. $\frac{1}{6}$

D. $\frac{2}{3}$

(From Unit 5, Lesson 9.)


CC BY Open Up Resources. Adaptations CC BY IM.