Lesson 8: Ten as a Unit

- Let's explore teen numbers.

Warm-up: Which One Doesn't Belong: Groups of 10

Which one doesn't belong?

A

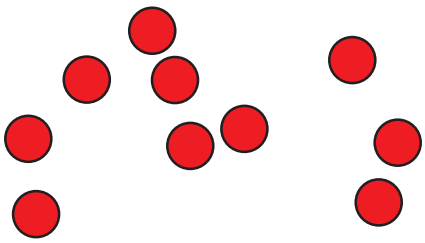

B

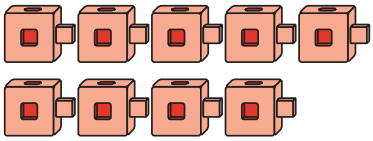

C

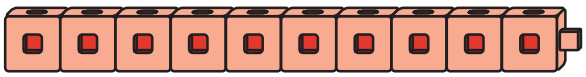

D

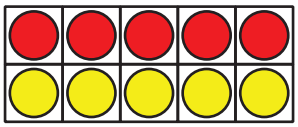

CC BY 2021 Illustrative Mathematics®

8.2:

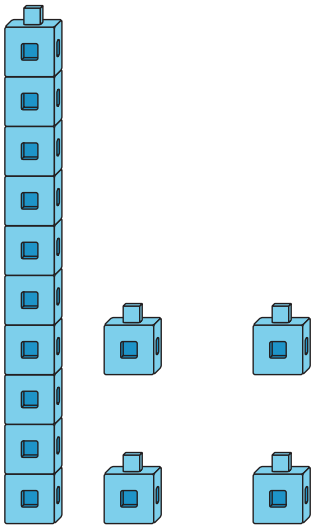

Building Teen Numbers

CC BY 2021 Illustrative Mathematics®

Choose 4 numbers to represent.
Circle them.

10 11 12 13 14 15 16 17 18 19

Use connecting cubes to show each number like Clare did.

What did you notice as you were showing each number?

CC BY 2021 Illustrative Mathematics®