Lesson 13 Practice Problems

1.

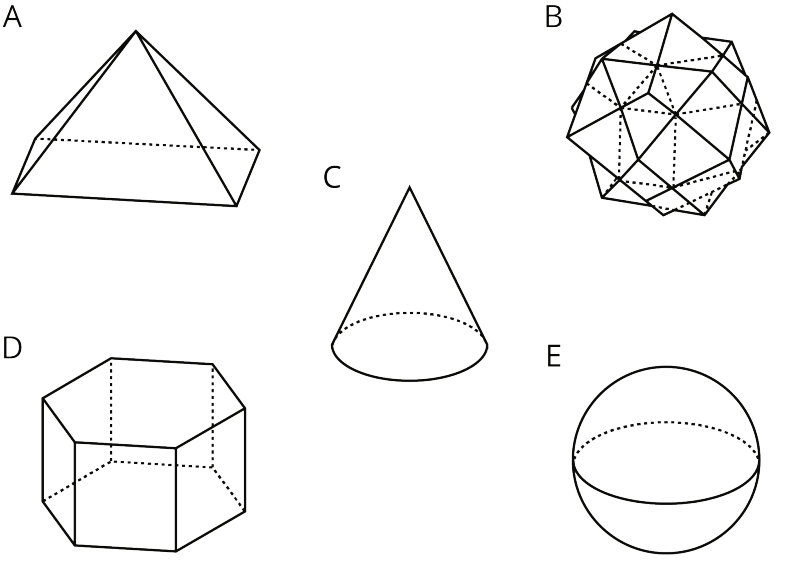

Select **all** the polyhedra.

A. A

B. B

C. C

D. D

E. E

2. a.

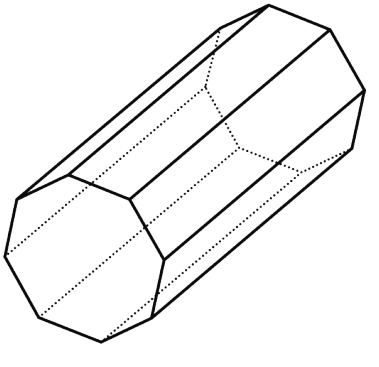

Is this polyhedron a prism, a pyramid, or neither? Explain how you know.

b. How many faces, edges, and vertices does it have?

CC BY Open Up Resources. Adaptations CC BY IM.

3.

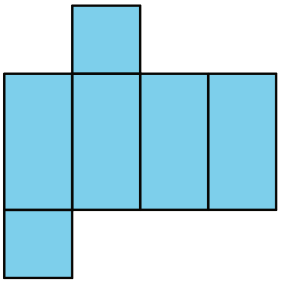

Tyler said this net cannot be a net for a square prism because not all the faces are squares.

   Do you agree with Tyler? Explain your reasoning.

4.

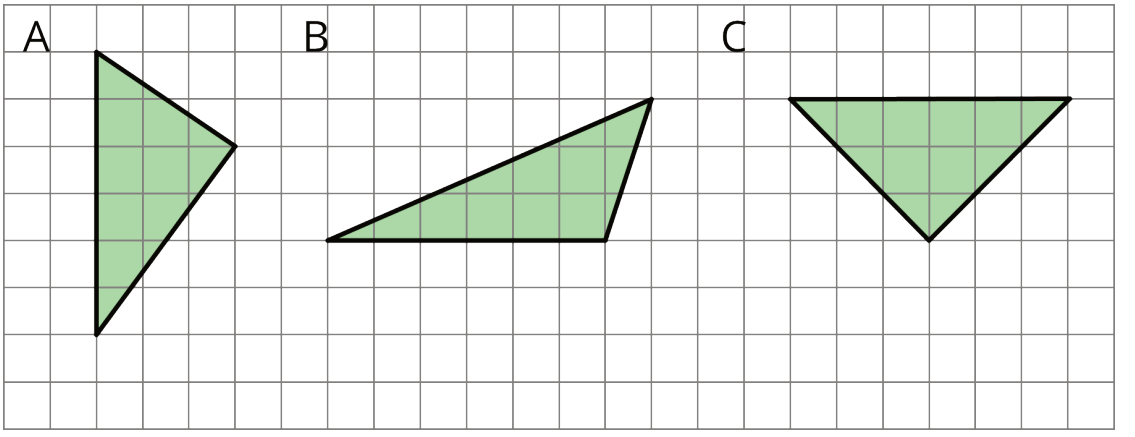

Explain why each of these triangles has an area of 9 square units.

(From Unit 1, Lesson 8.)

CC BY Open Up Resources. Adaptations CC BY IM.

5. a. A parallelogram has a base of 12 meters and a height of 1.5 meters. What is its area?

   b. A triangle has a base of 16 inches and a height of $\frac{1}{8}$ inches. What is its area?

   c. A parallelogram has an area of 28 square feet and a height of 4 feet. What is its base?

   d. A triangle has an area of 32 square millimeters and a base of 8 millimeters. What is its height?

(From Unit 1, Lesson 9.)

6.

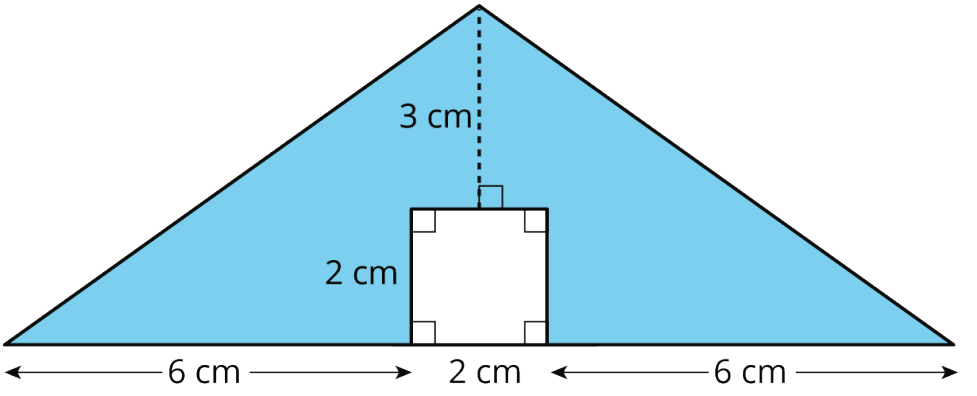

Find the area of the shaded region. Show or explain your reasoning.

E

(From Unit 1, Lesson 3.)

CC BY Open Up Resources. Adaptations CC BY IM.