Grade 5 Unit 5
Lesson 24
CC BY 2021 Illustrative Mathematics®

Unit 5 Lesson 24: Divide Decimals by Whole Numbers

WU Estimation Exploration: Divide by Whole Numbers (Warm up)

Student Task Statement

What is the value of $0.42 \div 5$?

Record an estimate that is:

too low	about right	too high

1 Whole Number Groups

Student Task Statement

1.

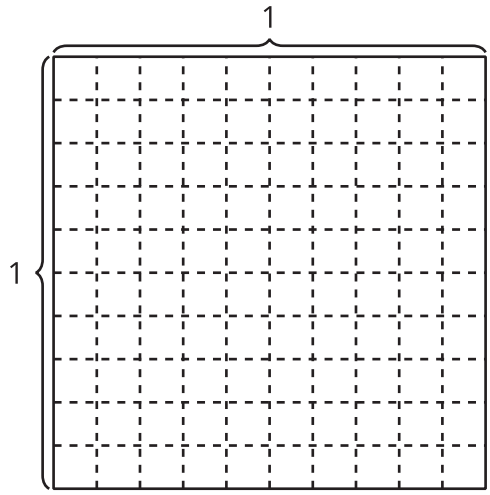

Find the value of the expression $0.8 \div 4$. Explain or show your reasoning.

2.

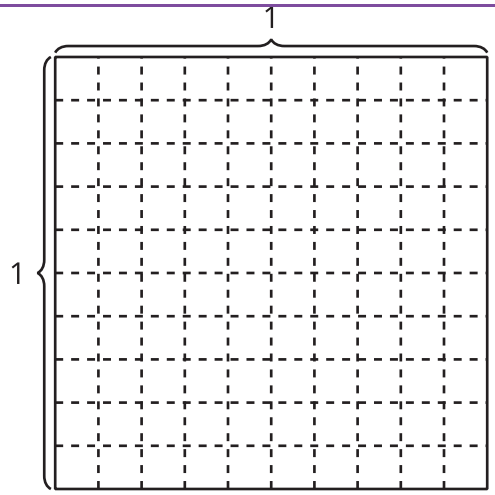

Find the value of the expression $0.6 \div 3$. Explain or show your reasoning.

3.

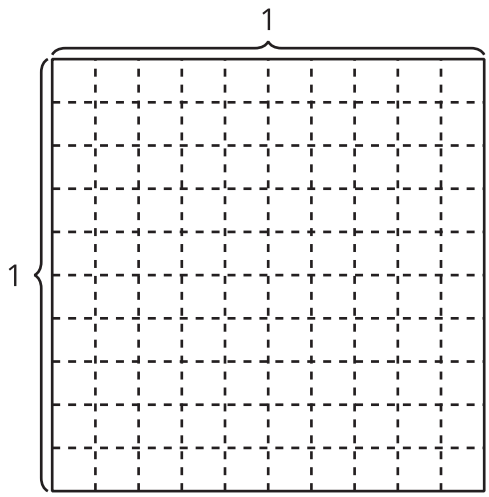

Find the value of $0.5 \div 2$. Explain or show your reasoning.

4.

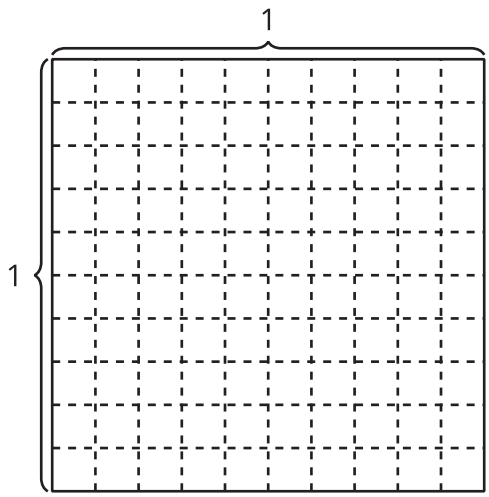

Find the value of $0.75 \div 5$. Explain or show your reasoning.

2 Evaluate Expressions

Student Task Statement

1. Find the value of each expression.

   a. $60 \div 5$

   b. $6 \div 5$

   c. $0.6 \div 5$

2. Find the value of each expression.

   a. $0.7 \div 2$

   b. $0.45 \div 5$