# Lesson 14: Let’s Compare

- Let’s compare numbers.


CC BY 2021 Illustrative Mathematics®

## 14.1: Which is More?

- Each partner spins a spinner.
- Each partner shows the number any way they choose.
- Compare with your partner.
- Which number is more?


CC BY 2021 Illustrative Mathematics®

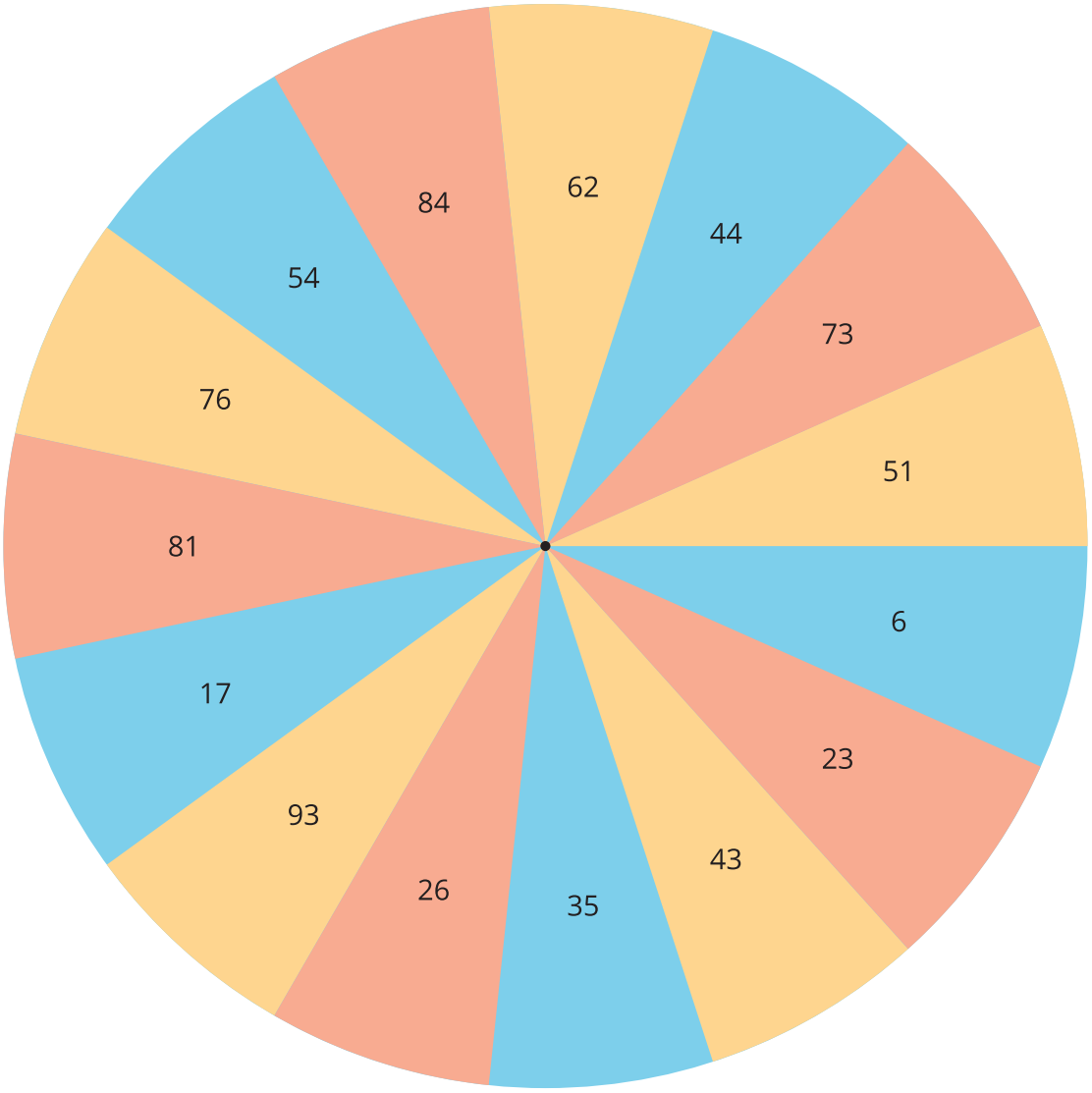

Spinner A:

CC BY 2021 Illustrative Mathematics®

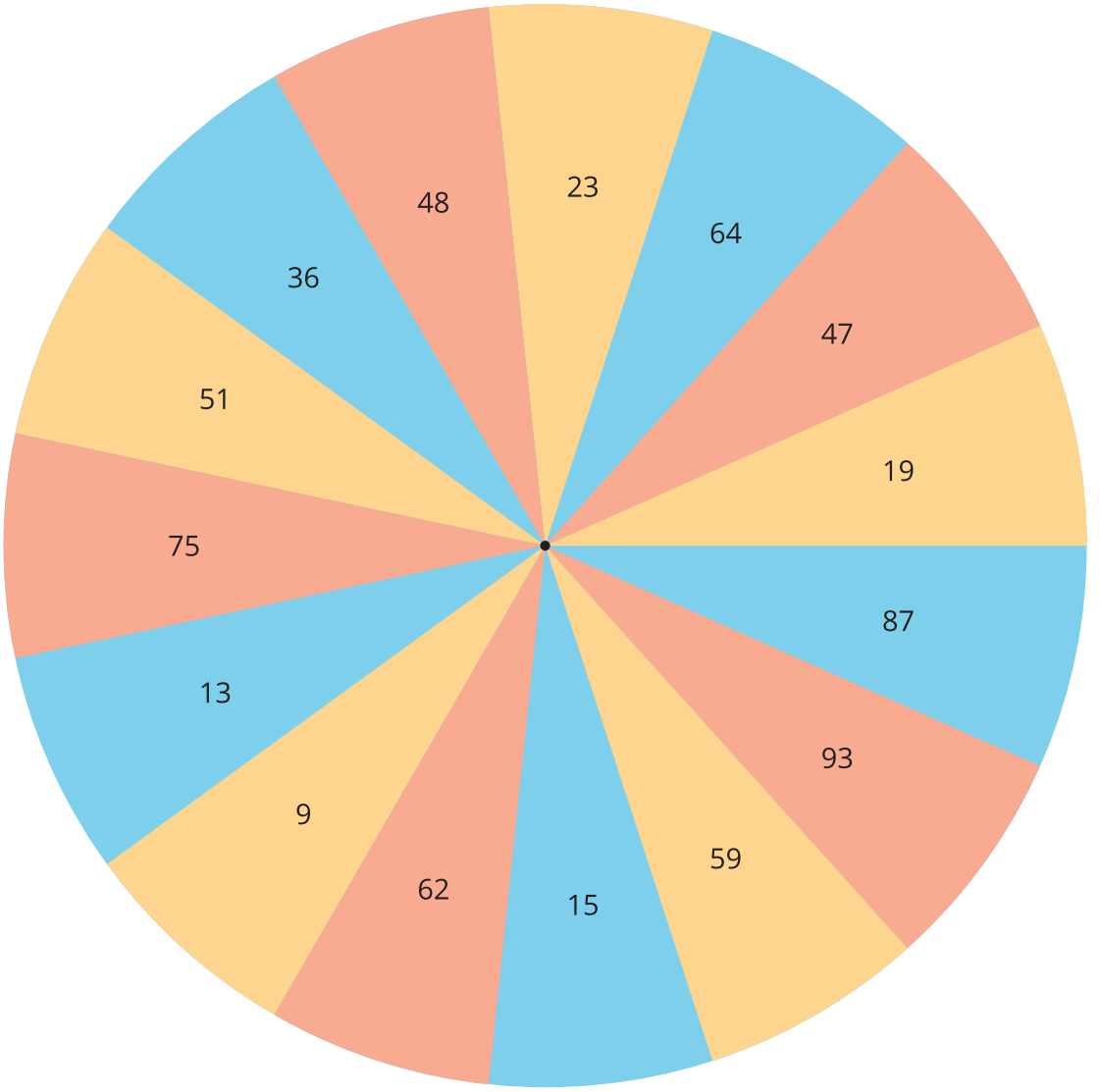

Spinner B:

CC BY 2021 Illustrative Mathematics®

## 14.2: Elena and Noah Compare Numbers

1. Elena says 75 is greater than 65 because 7 is greater than 6.
   What do you think Elena means?
   How could Elena be more clear?

2. Noah says 39 is greater than 41 because it has a 9 and 9 is the greatest number.
   Do you agree with Noah?
   What could you tell Noah to help him compare these numbers?


CC BY 2021 Illustrative Mathematics®

# 14.3: Centers: Choice Time

Choose a center.

Write Numbers

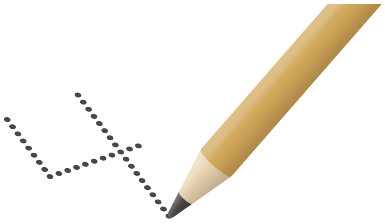

Grab and Count

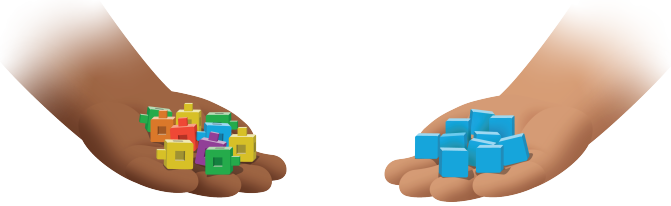

Five in a Row

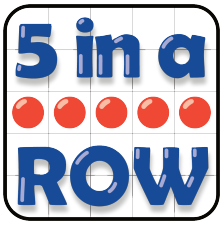



CC BY 2021 Illustrative Mathematics®