Grade 1 Unit 7
Lesson 1
CC BY 2021 Illustrative Mathematics®

Unit 7 Lesson 1: Shapes That Are Solid

WU Which One Doesn't Belong: Shapes (Warm up)

Student Task Statement

Which one doesn't belong?

A

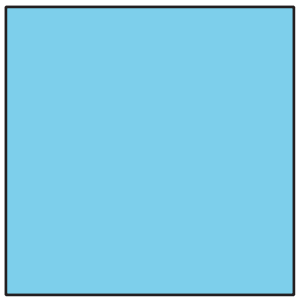

B

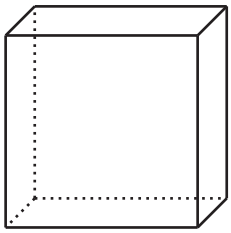

C

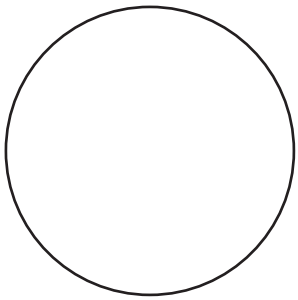

D

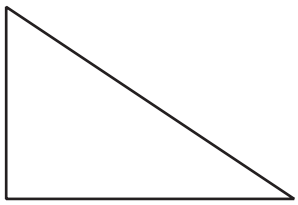

1 Sort Solid Shapes

Student Task Statement

1.

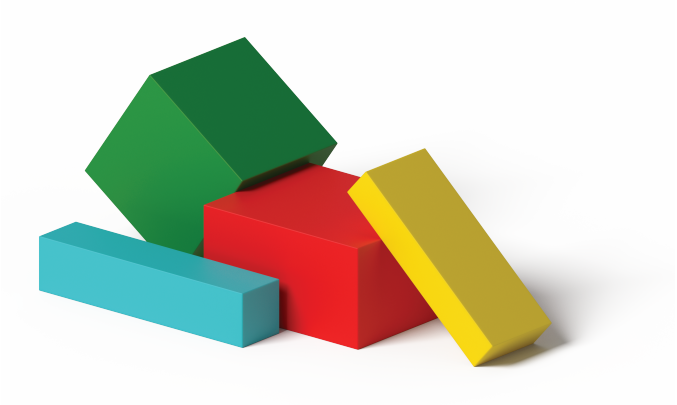

Sort some of the shapes into categories in a way that makes sense to you. Explain how you sorted the shapes.
2. Sort some of your shapes into categories in a different way. Explain how you sorted the shapes.

2 Describe and Find Shapes

Student Task Statement

- Pick a bag.
- Each partner feels the shape in the bag without looking at it and thinks about which shape it is.
- Each partner tells which shape they think it is and why.
- Look in the bag to check.
- Pick a different bag.