Lesson 24: Relate Counting to Addition and Subtraction

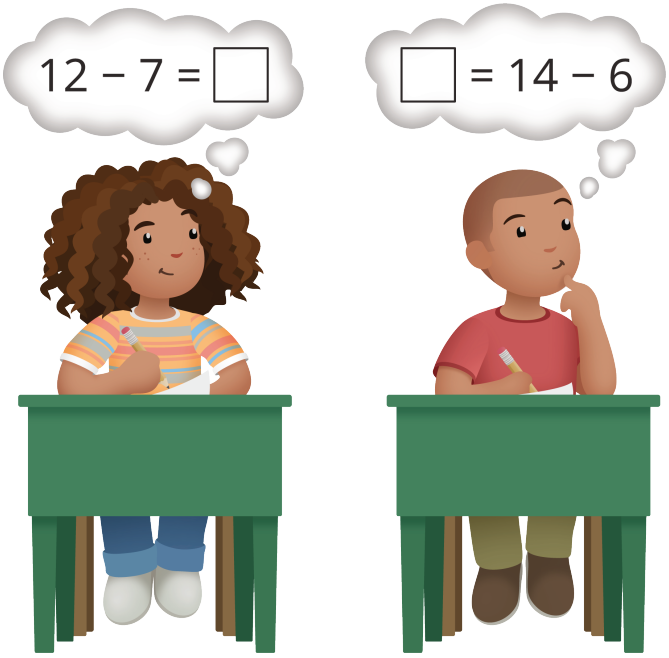

- Let's subtract by counting on or taking away.

CC BY 2021 Illustrative Mathematics®

24.1: Different Ways to Subtract

Yesterday, we saw Diego's method to find the value of $15 - 8$.

Diego's way

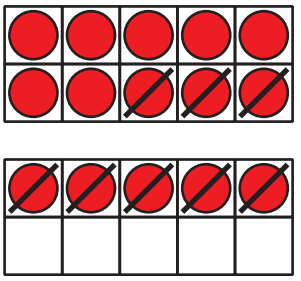

Tyler's way

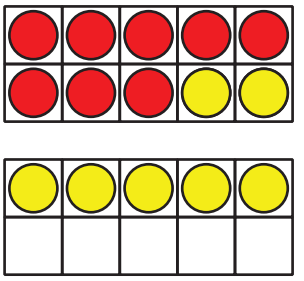

Find the value of each difference using Diego's way, then using Tyler's way.

Diego's Way

Tyler's Way

1. $16 - 3$

CC BY 2021 Illustrative Mathematics®

Diego's Way	Tyler's Way
2. $17 - 8$	
3. $18 - 15$	

CC BY 2021 Illustrative Mathematics®

24.2: Find the Number That Makes Each Equation True

Find the number that makes each equation true.
Be sure you can explain your thinking in a way that others will understand.

Set A:

1. $12 - 7 = \square$

2. $18 - 5 = \square$

CC BY 2021 Illustrative Mathematics®

3. $\square = 14 - 6$

4. $15 - 12 = \square$

5. $13 - 4 = \square$

CC BY 2021 Illustrative Mathematics®

Set B:

1. $5 + \square = 18$

2. $13 = \square + 6$

3. $20 = 15 + \square$

CC BY 2021 Illustrative Mathematics®