Grade 1 Unit 1
Lesson 11
CC BY 2021 Illustrative Mathematics®

Unit 1 Lesson 11: Class Pet Surveys

WU Notice and Wonder: Tally Marks (Warm up)

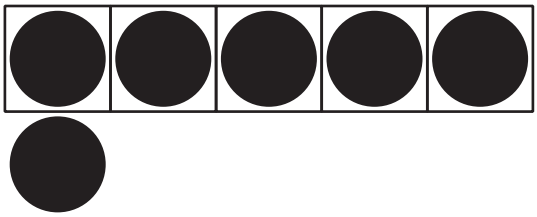

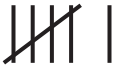

Student Task Statement

What do you notice?
What do you wonder?

1 Jada's Class Pet Survey

Student Task Statement

Jada took a survey of her classmates and asked, "Which animal would make the best class pet?"

She showed their responses.

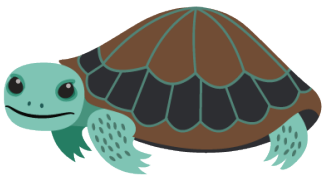	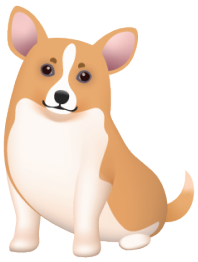	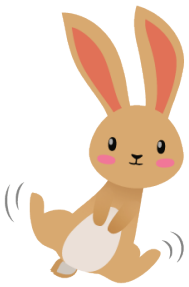
turtle	dog	rabbit
𝍸 |	||	𝍸 𝍸 ||

Decide whether each statement is true or false.

Be ready to explain why.

1. There are 12 votes for rabbit.

   True or False

2. There are 18 votes all together.

   True or False

3. 14 students voted for turtle or rabbit.

   True or False

4.

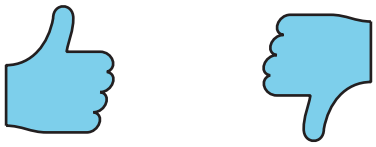

8 students voted for dog or turtle.

True or False

2 Interpret Data About Class Pets

Student Task Statement

Tyler asked the same survey question to his classmates.
He showed their responses.

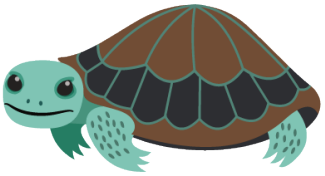 turtle	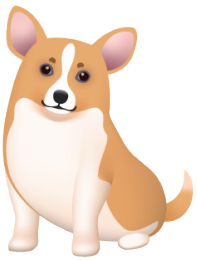 dog	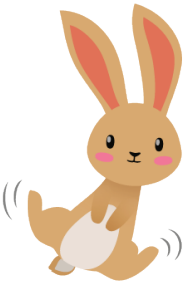 rabbit
𝍸 ||||	𝍸	𝍸

Write 3 things that you learned about Tyler's survey data from the representation.

1.
2.
3.

3 Centers: Choice Time

Student Task Statement

Choose a center.

What's Behind My Back

Check it Off

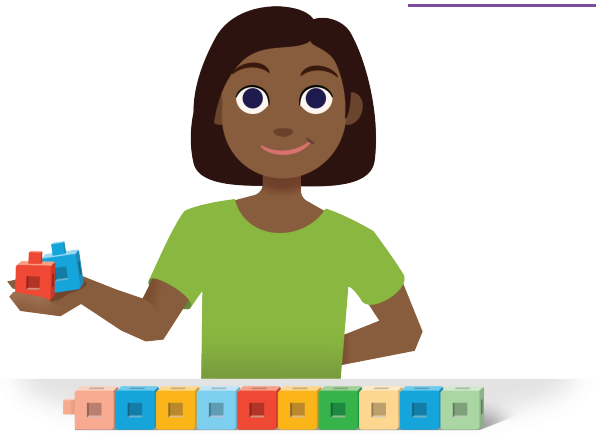

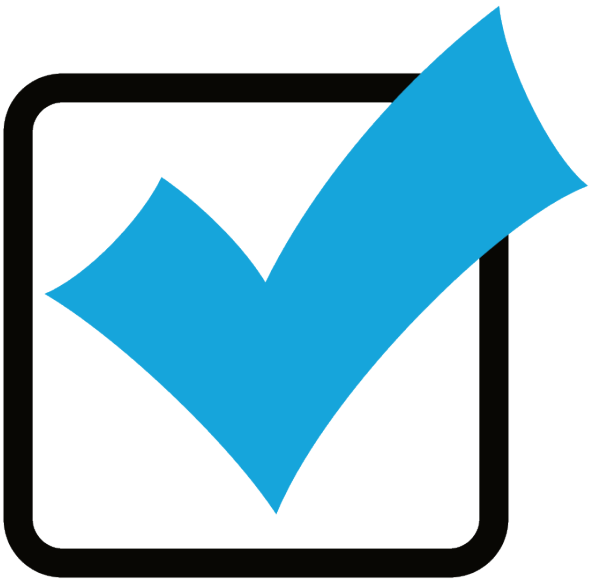

Five in a Row: Addition and Subtraction

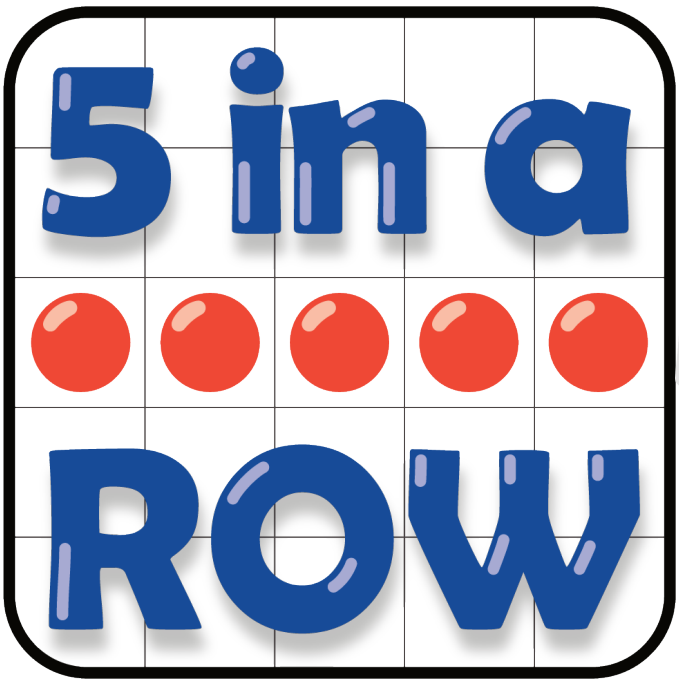

Find the Pair

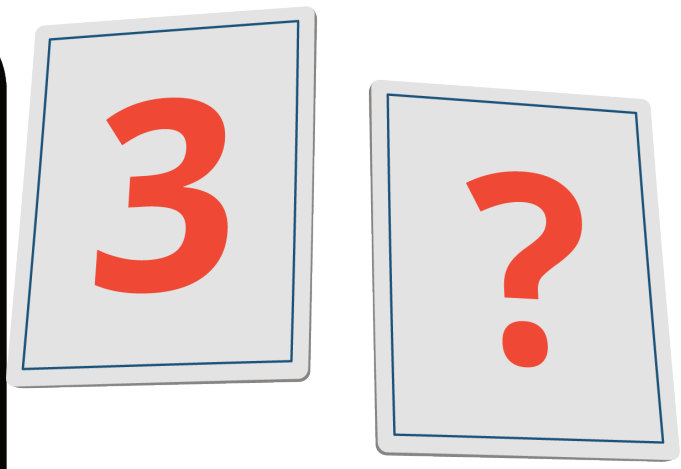