Grade 2 Unit 7
Lesson 13
CC BY 2021 Illustrative Mathematics®

Unit 7 Lesson 13: Decompose Tens or Hundreds

WU Which One Doesn't Belong: Blocks and Blocks (Warm up)

Student Task Statement

Which one doesn't belong?

A

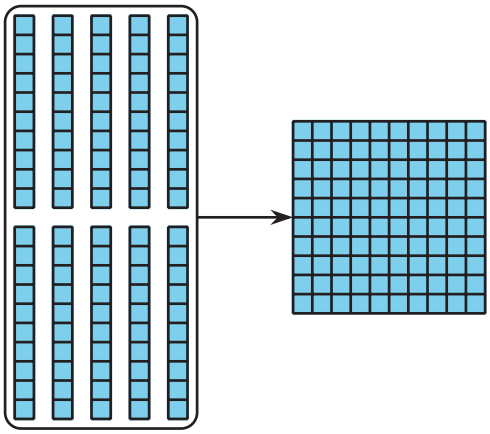

B

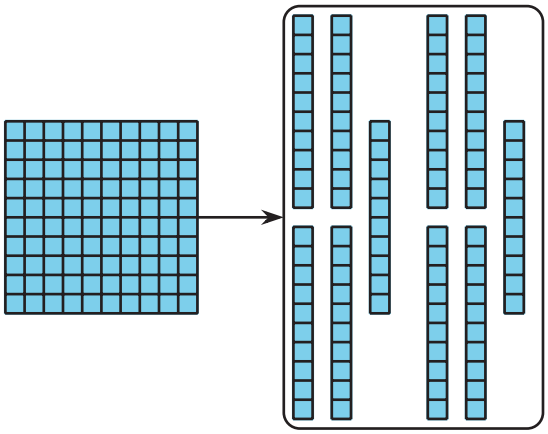

C

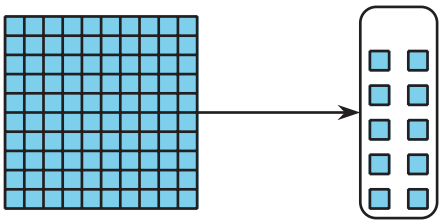

D

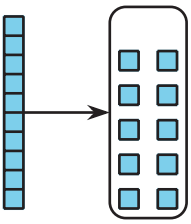

1 Subtract with Base-ten Diagrams

Student Task Statement

Mai used base-ten blocks to find the value of $336 - 52$. Then, she started making a diagram to show her work.

Explain what Mai did in Step 2. Show what Mai should do next to find the difference.

Step 1

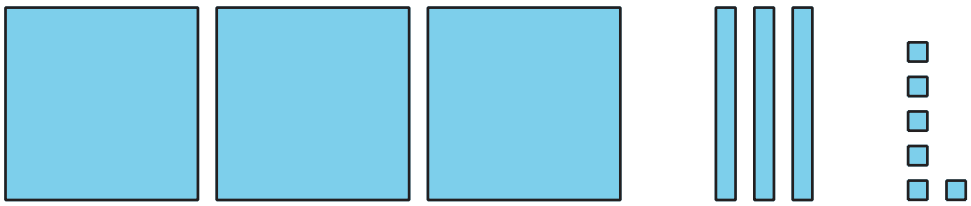

Step 2

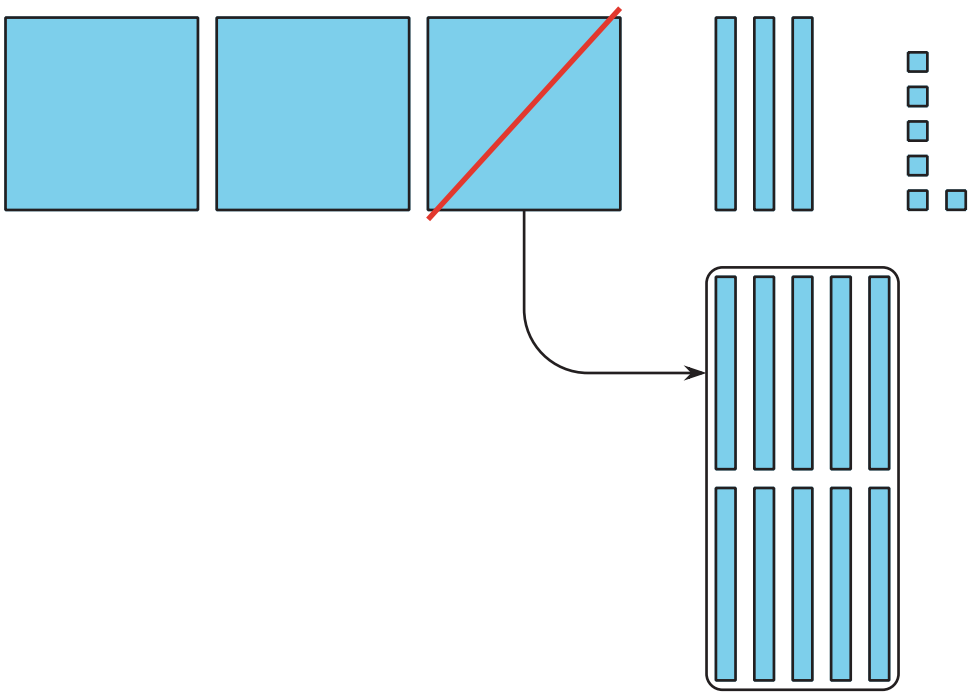

1. Write each expression next to the matching diagram. Then find the value of each difference.

   $244 - 28$ $\qquad$ $256 - 64$ $\qquad$ $244 - 64$

   a.

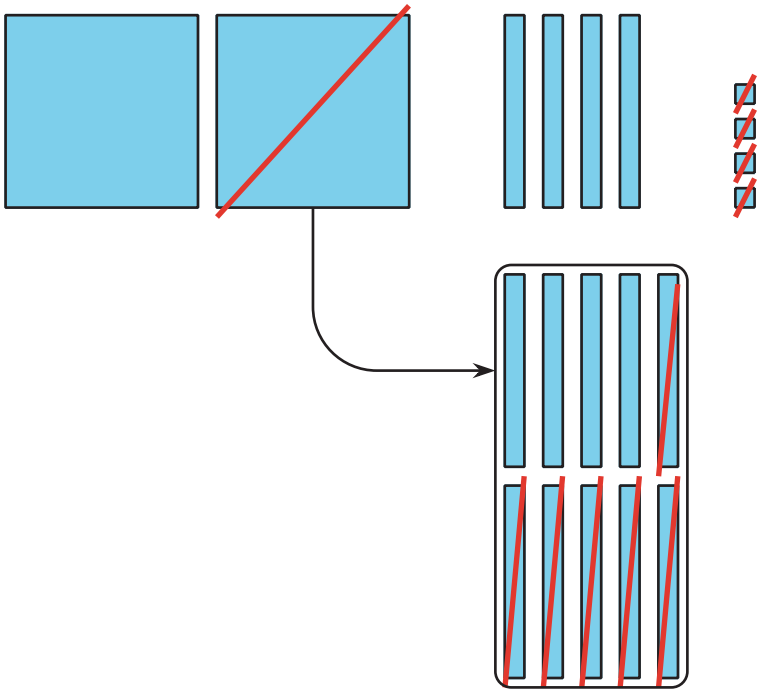

b.

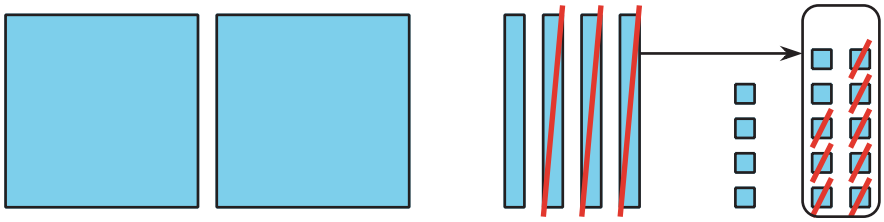

c.

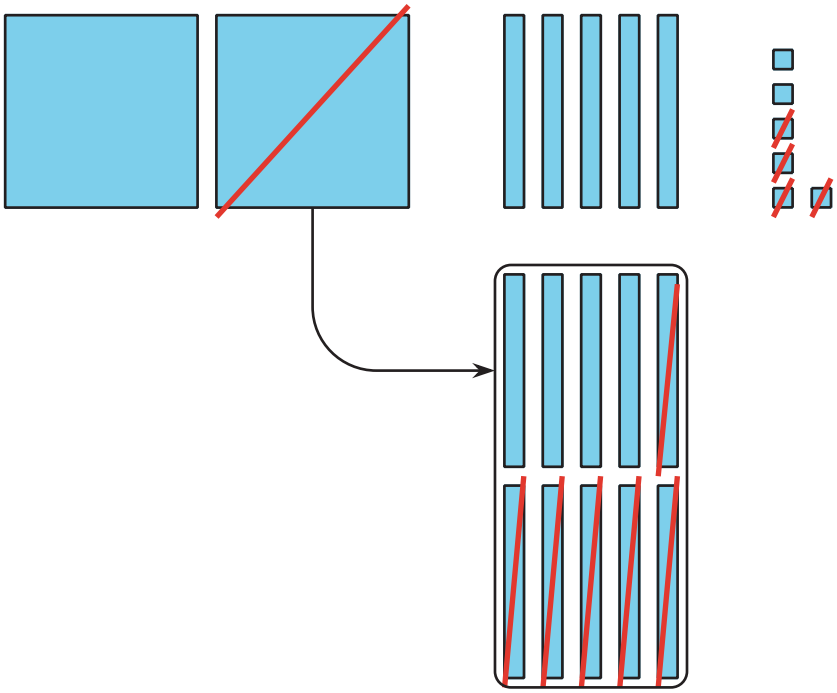

2 Decompose a Ten or Hundred

Student Task Statement

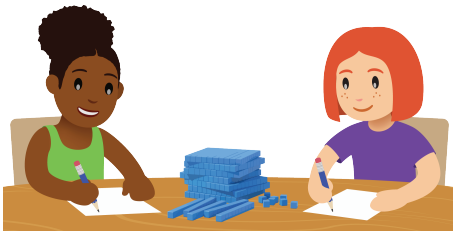

Find the value of each difference. Show your thinking. Try Mai's way for one expression.

1. $245 - 28$
2. $352 - 71$
3. $364 - 182$
4. $293 - 147$
5. Share how you found the value of one of the expressions to your partner. Use the sentence frames to help explain:
    - "First, I . . ."
    - "Next, I . . ."
    - "Then, I . . ."
    - "Last , I . . ."