Grade 1 Unit 1
Lesson 2
CC BY 2021 Illustrative Mathematics®

Unit 1 Lesson 2: Explore Expressions and Sums

WU Choral Count: Count to 41 (Warm up)

Student Task Statement

1 Matching Dot Cards and Expressions

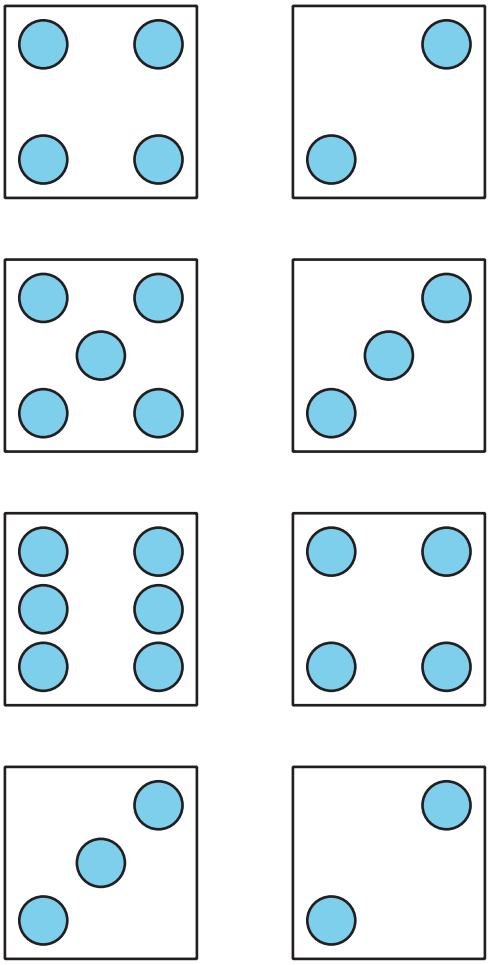

Student Task Statement

Match each pair of dots to an expression. Then, find the total.

expression	total
$3 + 2$	
$4 + 2$	
$5 + 3$	
$6 + 4$	
$4 + 3$	

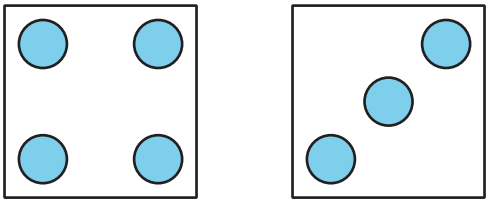

Draw the missing dots to match the expression. Then, find the total.

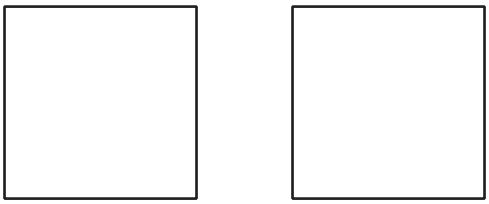

Expression: $4 + 2$

Total: _____

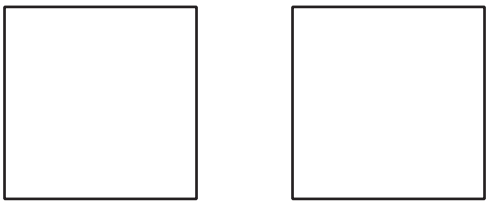

Expression: $5 + 2$

Total: _____

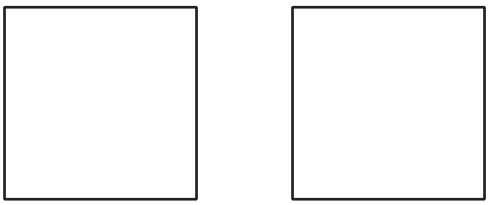

Expression: $2 + 6$

Total: _____

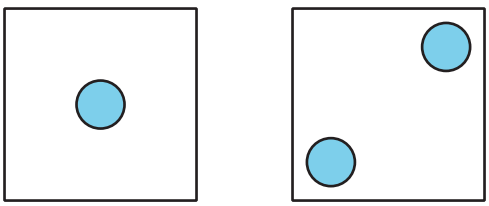

Write the missing expression to match the dots. Then, find the total.

Expression: _____

Total: _____

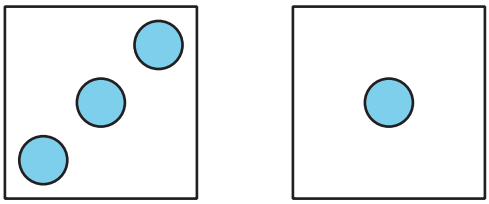

Expression: _____

Total: _____

2 Introduce: Check it Off, Add within 10

Student Task Statement