Lesson 5: Function Representations

- Let's examine different representations of functions.

5.1:

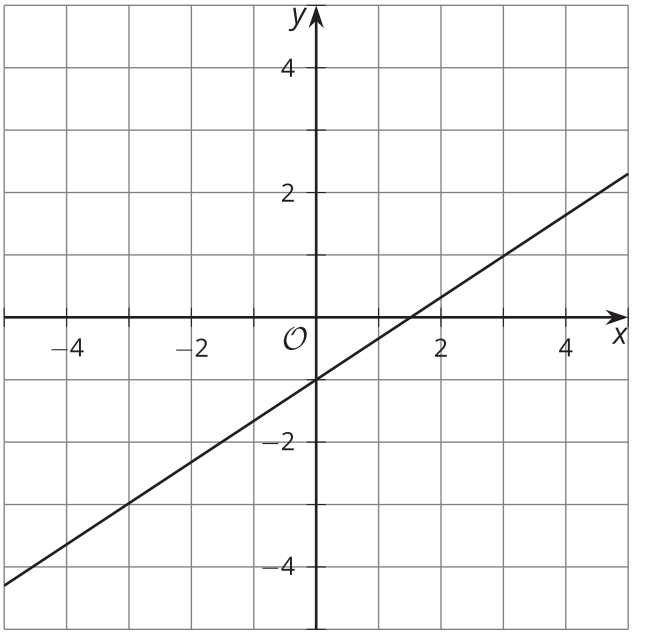

Notice and Wonder: Representing Functions

What do you notice? What do you wonder?

$f(x) = \frac{2}{3}x - 1$

x	y
-1	$-\frac{5}{3}$
0	-1
1	$-\frac{1}{3}$
2	$\frac{1}{3}$
3	1

CC BY 2019 by Illustrative Mathematics®

5.2: A Seat at the Tables

Use the equations to complete the tables.

1. $y = 3x - 2$

x	y
1	
3	
-2	

2. $y = 5 - 2x$

x	y
0	
3	
5	

3. $y = \frac{1}{2}x + 2$

x	y
-4	
3	
6	

CC BY 2019 by Illustrative Mathematics®

4.

x	$y = 2x - 10$
3	
7	
-8	

5.3: Function Finder

1. Use the values in the table to graph a possible function that would have the values in the table.

   a.

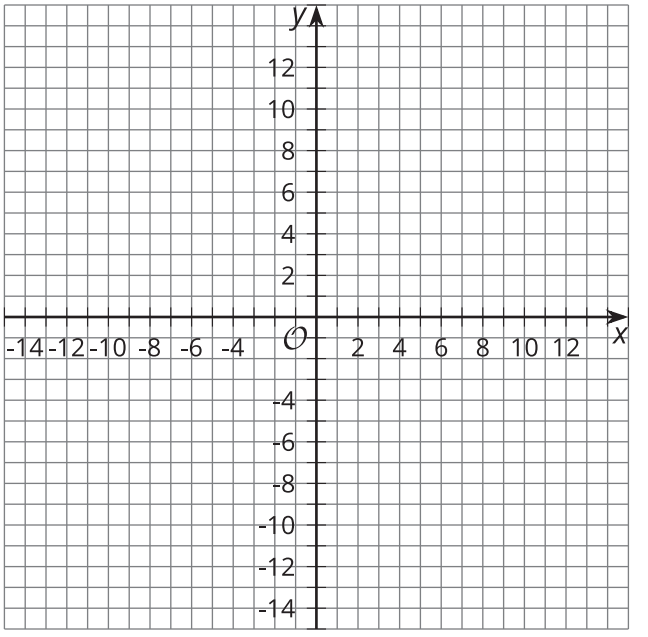

x	y
1	3
2	5
3	7
5	11

CC BY 2019 by Illustrative Mathematics®

b.

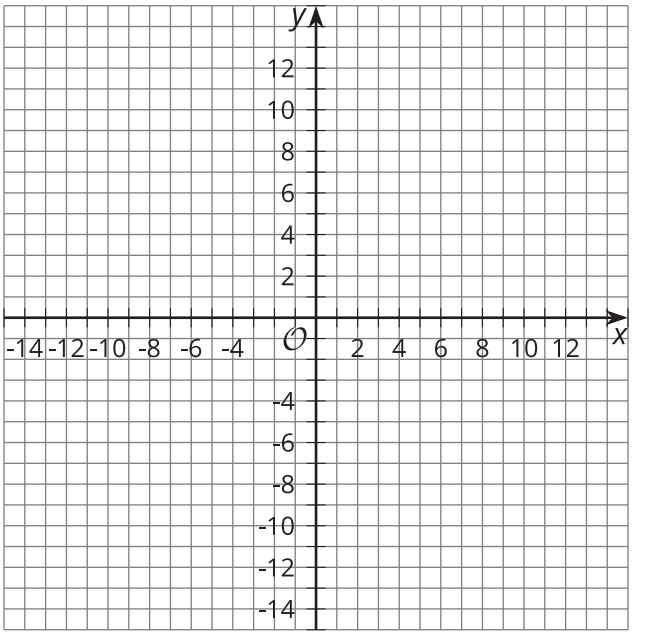

x	y
-2	0
0	1
2	2
4	3

c.

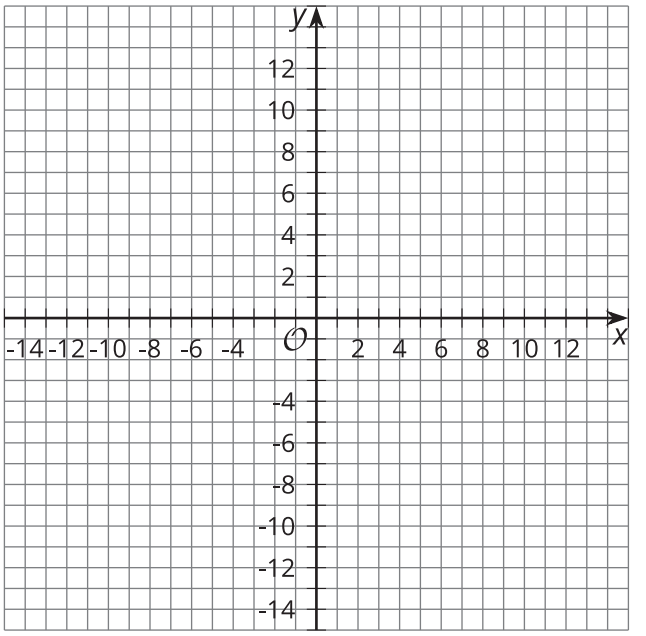

x	y
-2	14
-1	12
1	8
2	6

CC BY 2019 by Illustrative Mathematics®

2. For each of the tables and graphs, write a linear equation (like $y = ax + b$) so that the table can be created from the equation.

3. Invent your own linear equation. Then, create a table or graph, including at least 4 points, to trade with your partner. After getting your partner's table or graph, guess the equation they invented.

CC BY 2019 by Illustrative Mathematics®