Kindergarten Unit 5
Lesson 12
CC BY 2021 Illustrative Mathematics®

Unit 5 Lesson 12: How Many Are Missing?

WU Which One Doesn't Belong: 10-frames (Warm up)

Student Task Statement

Which one doesn't belong?

A

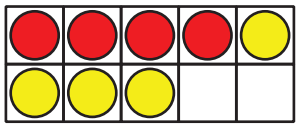

B

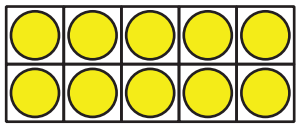

C

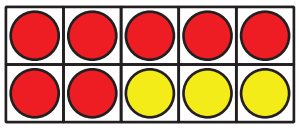

D

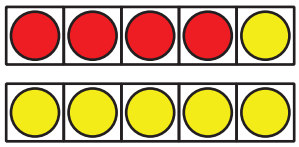

1 Shake, Spill, and Arrange with 10

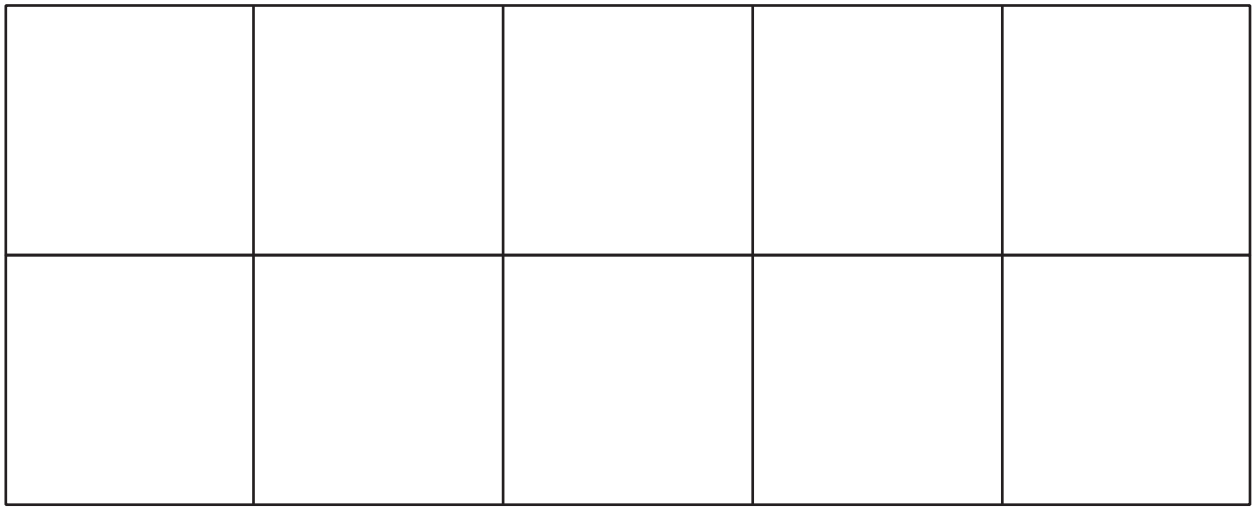

Student Task Statement

$10 = 5 + 5$	$10 = 9 + 1$	$10 = 4 + 6$
$10 = 2 + 8$	$10 = 6 + 4$	$10 = 3 + 7$
$10 = 1 + 9$	$10 = 8 + 2$	$10 = 5 + 5$

2 How Many to Fill the 10-frame?

Student Task Statement

1.

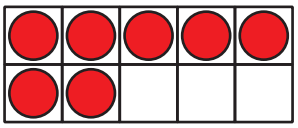

_____

$10 = 7 + 3$ $10 = 8 + 2$ $10 = 5 + 5$

2.

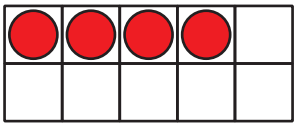

_____

$10 = 8 + 2$ $10 = 1 + 9$ $10 = 4 + 6$

3.

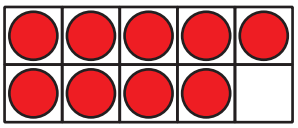

_____

$10 = 9 + 1$ $10 = 5 + 5$ $10 = 7 + 3$

4.

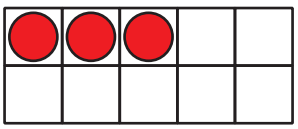

_____

$10 = 5 + 5$ $10 = 3 + 7$ $10 = 2 + 8$

5.

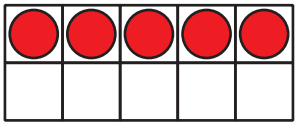

_____

$10 = 9 + 1$ $10 = 6 + 4$ $10 = 5 + 5$

6.

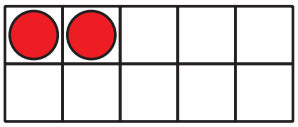

_____

$10 = 1 + 9$ $10 = 2 + 8$ $10 = 4 + 6$

3 Centers: Choice Time

Student Task Statement

Choose a center.

Shake and Spill

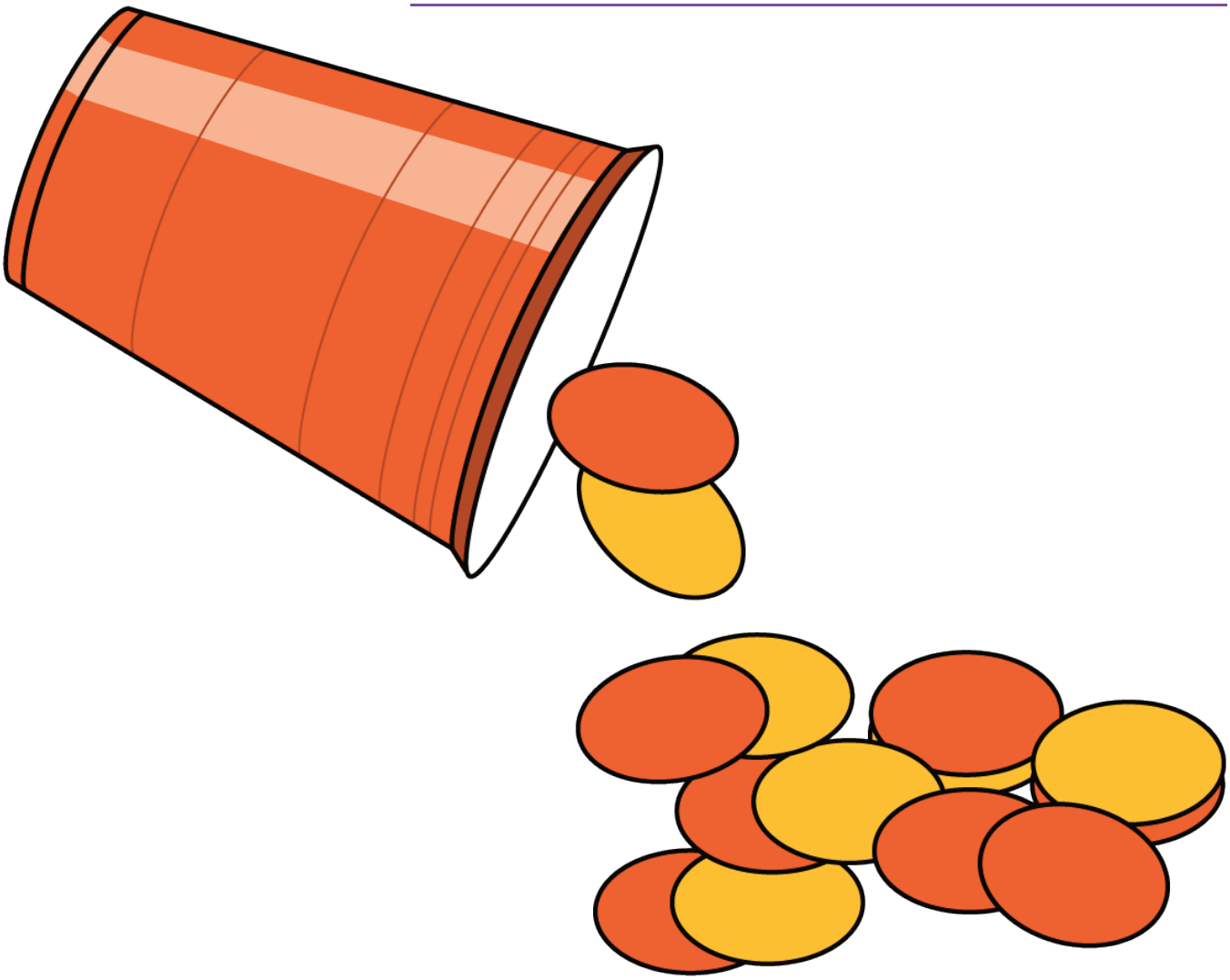

Counting Collections

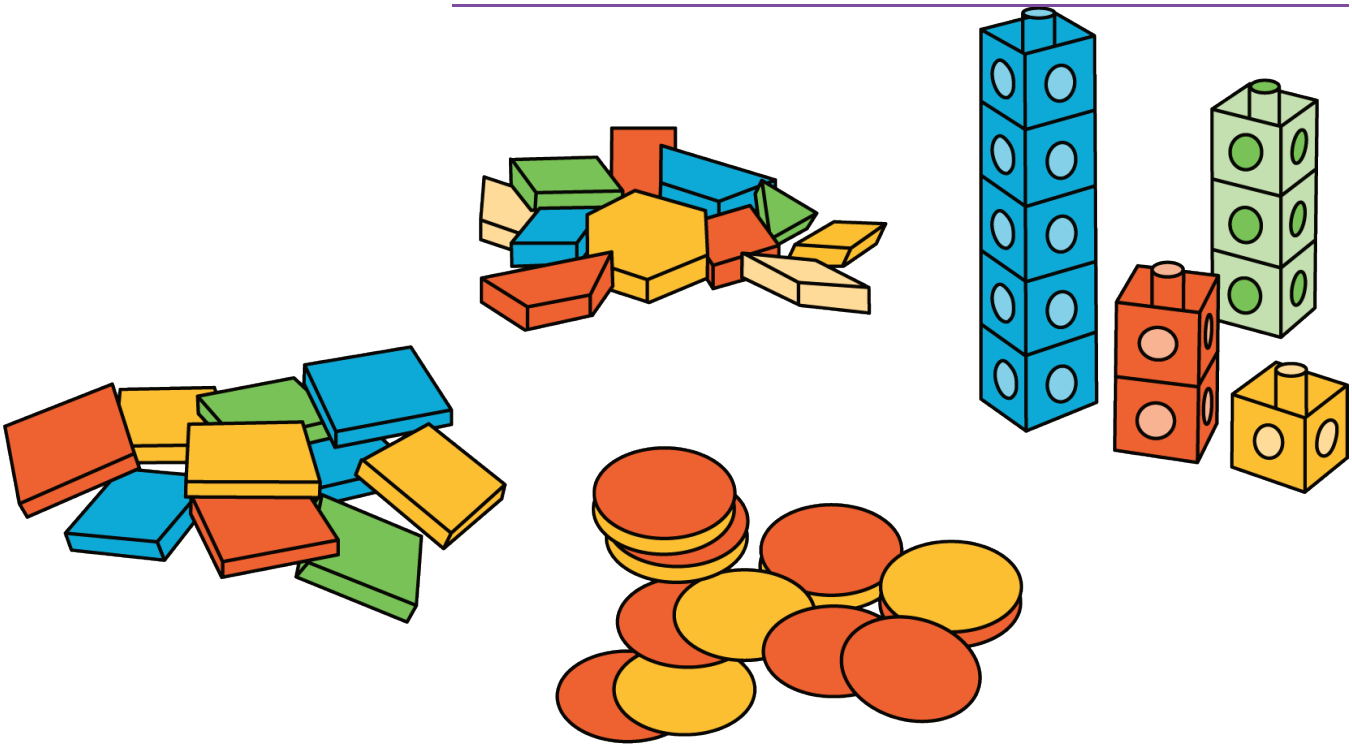

Roll and Add

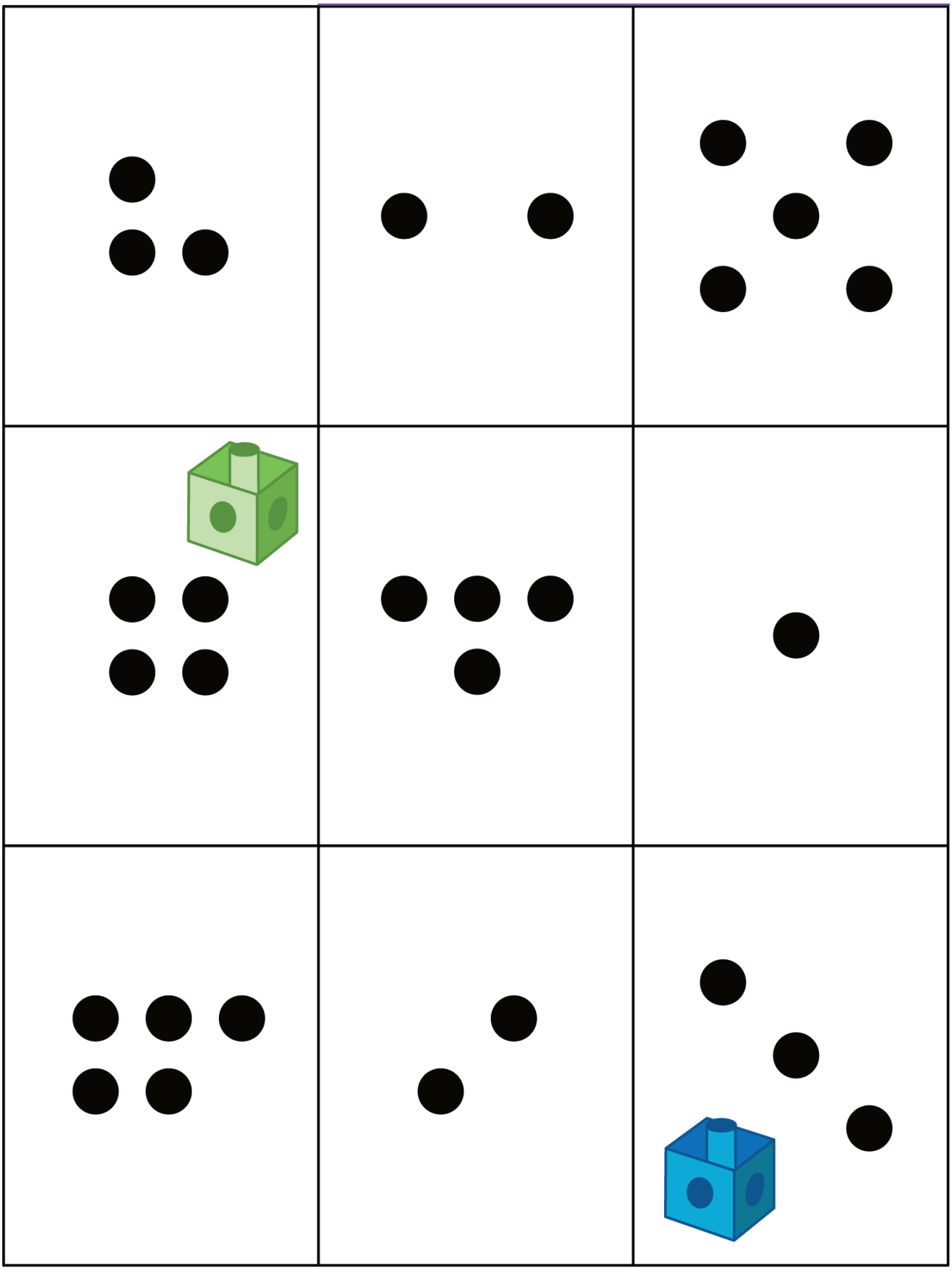

Images for Activity Synthesis

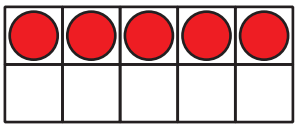

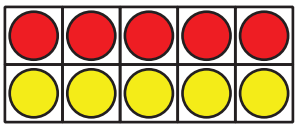