Grade 2 Unit 4
Lesson 1
CC BY 2021 Illustrative Mathematics®

Unit 4 Lesson 1: Whole Numbers on the Number Line

WU Notice and Wonder: Rulers and Number Lines (Warm up)

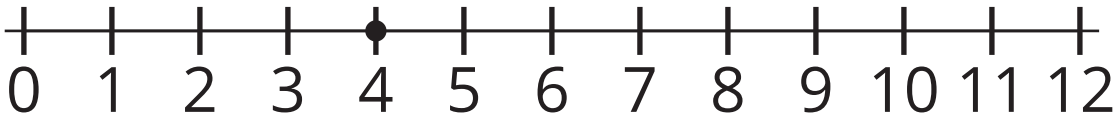

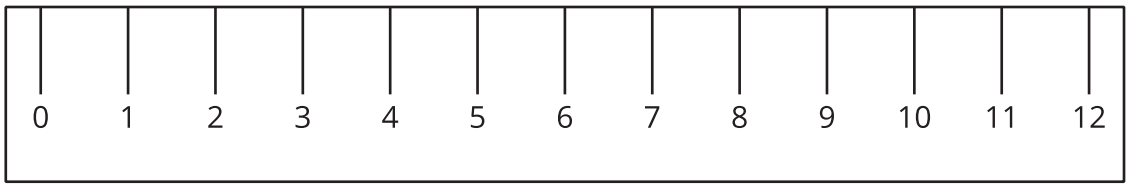

Student Task Statement

What do you notice? What do you wonder?

1 What is a Number Line?

Student Task Statement

1.

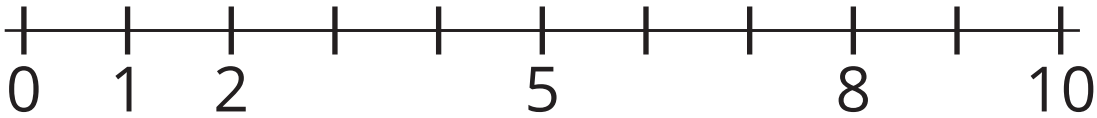

Label each tick mark with the number it represents.

2. Locate 6 on the number line. Mark it with a point.
3. Locate a number on the number line that is greater than 6. Mark it with a point.
4.

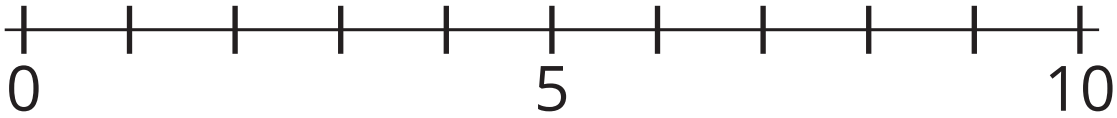

Label each tick mark with the number it represents.

5. Locate 9 on the number line. Mark it with a point.

6. Locate a number on the number line that is less than 9. Mark it with a point.

2 Make Your Own Number Line

Student Task Statement

1. Make a number line that goes from 0 to 20.
2. Locate 13 on your number line. Mark it with a point.
3. Locate 3 on your number line. Mark it with a point.
4. Compare your number line with your partner's.