Grade 1 Unit 6
Lesson 6
CC BY 2021 Illustrative Mathematics®

Unit 6 Lesson 6: Measure with Paper Clips

WU Estimation Exploration: Length of the Desk (Warm up)

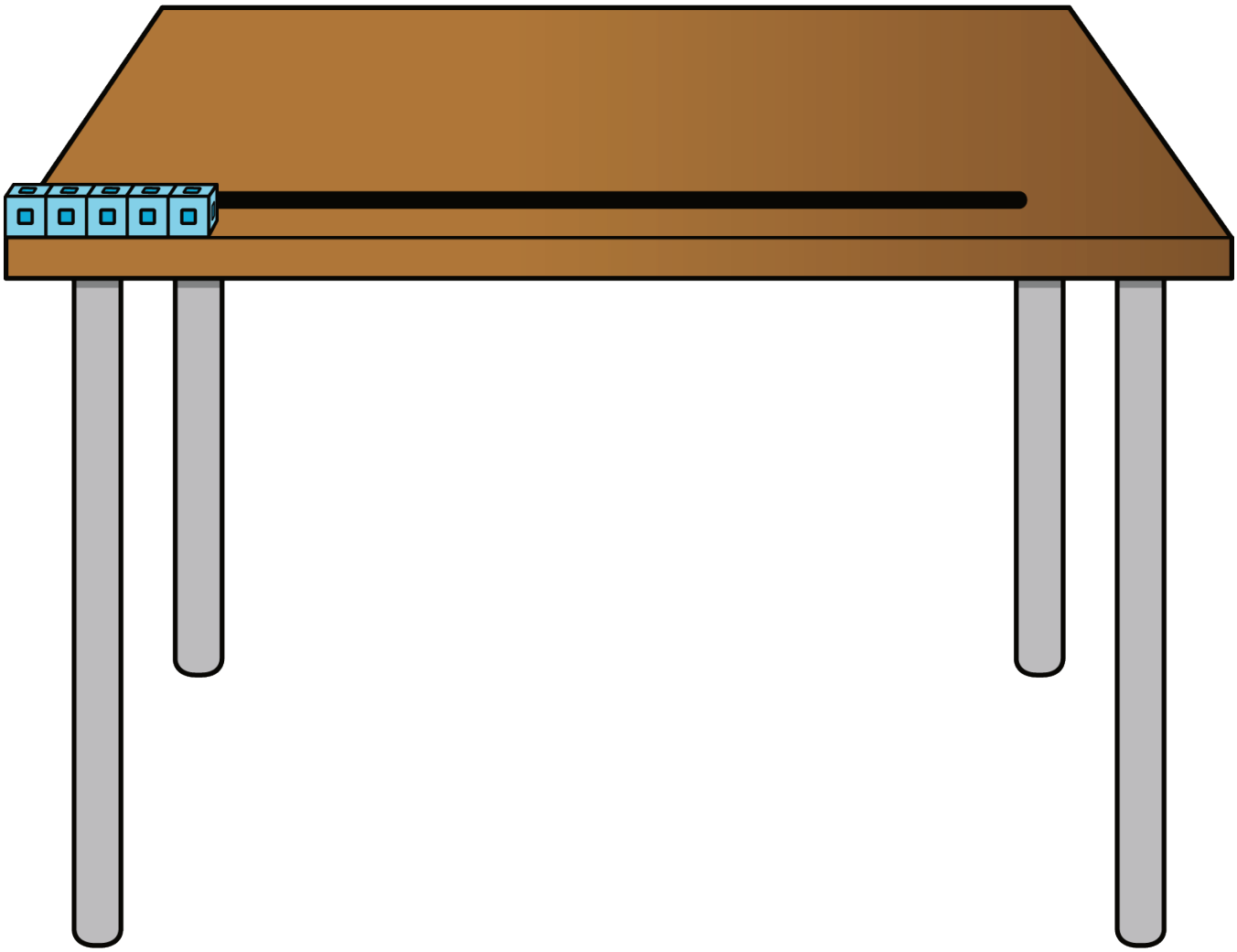

Student Task Statement

How long is the desk?

Record an estimate that is:

too low	about right	too high

1 Measure with Paper Clips

Student Task Statement

2 Measure Our Workbook

Student Task Statement

Circle whether you agree or disagree with each student.

Explain why you agree or disagree.

1.

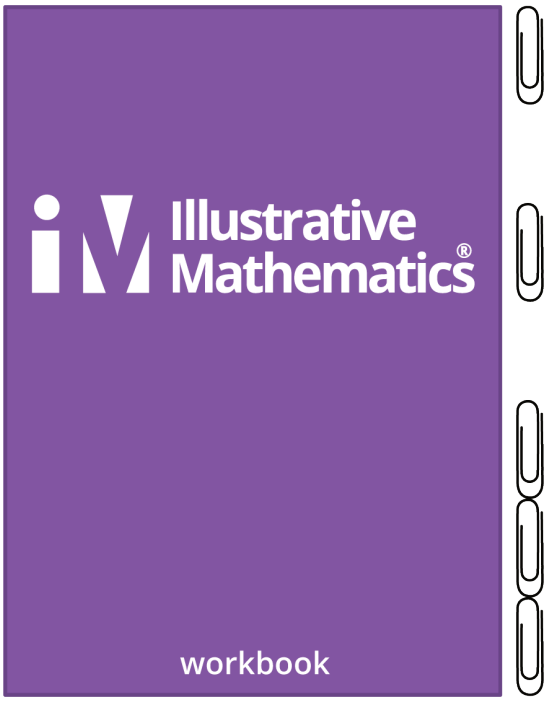

Andre says that his student workbook is 5 paper clips long.

Agree Disagree

I _____ because _____

2.

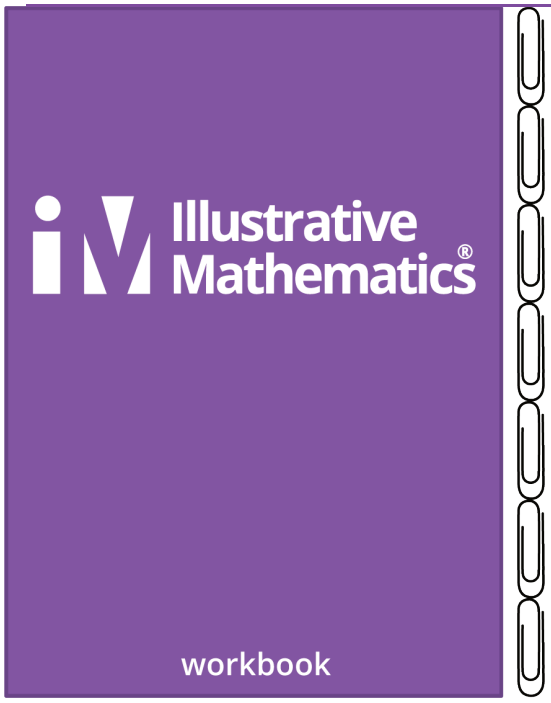

Tyler says the workbook is 7 paper clips long.

Agree Disagree

I _____ because _____

3.

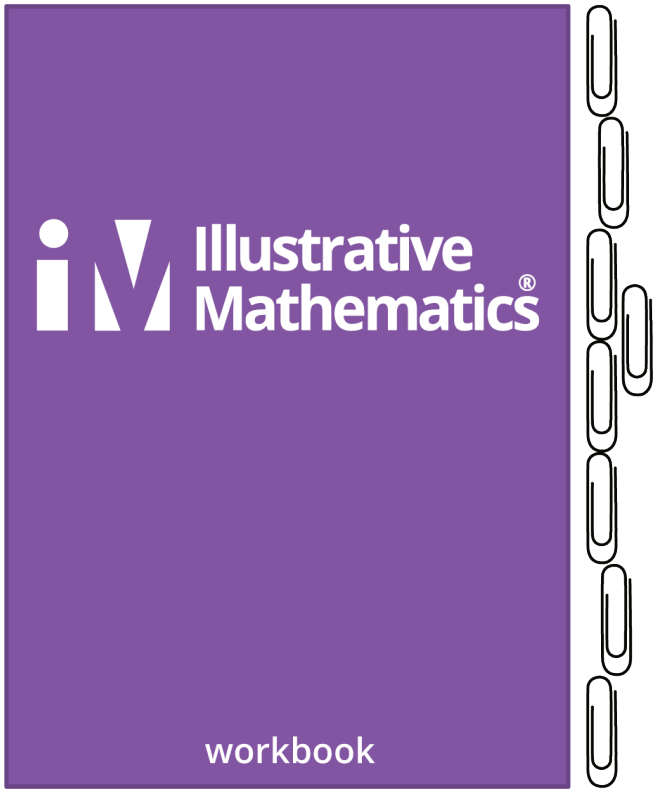

Clare says the workbook is 8 paper clips long.

Agree Disagree

I _____ because _____

3 Measure Strips of Tape

Student Task Statement

Use paper clips to measure each strip of tape.

1. The length of Tape A is _____ paper clips.
2. The length of Tape B is _____ paper clips.
3. The length of Tape C is _____ paper clips.
4. The length of Tape D is _____ paper clips.
5. The length of Tape E is _____ paper clips.
6. The length of Tape F is _____ paper clips.