Grade 2 Unit 4
Lesson 8
CC BY 2021 Illustrative Mathematics®

Unit 4 Lesson 8: Equations on a Number Line

WU Choral Count: Back by 10 (Warm up)

Student Task Statement

1 Represent Equations

Student Task Statement

Represent each equation on the number line.

1.

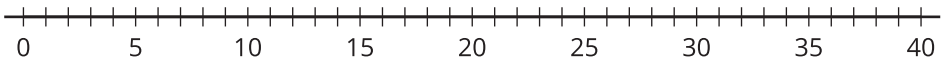

$15 + 7 = 22$

2.

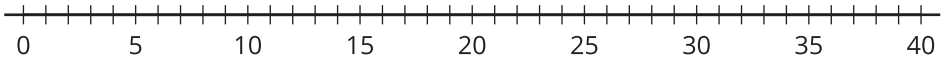

$18 - 6 = 12$

3.

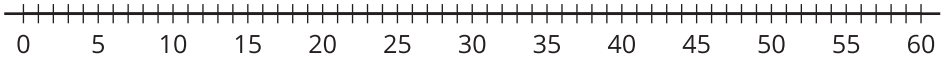

$46 + 7 = 53$

4.

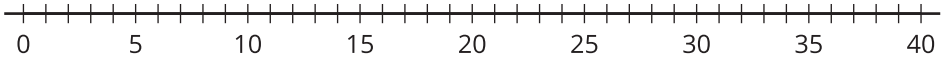

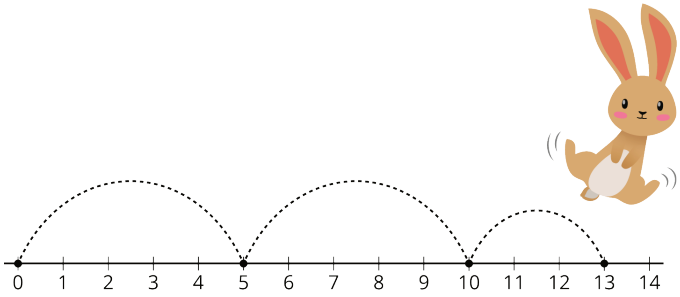

$33 - 9 = 24$

2 Write Equations

Student Task Statement

For each number line, write an equation that matches the diagram.

1.

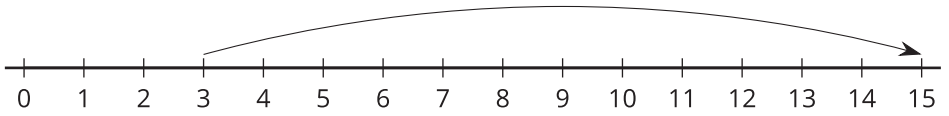

Equation:_____

2.

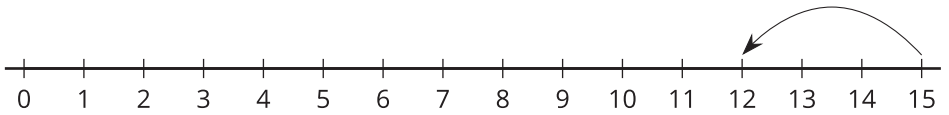

Equation:_____

3.

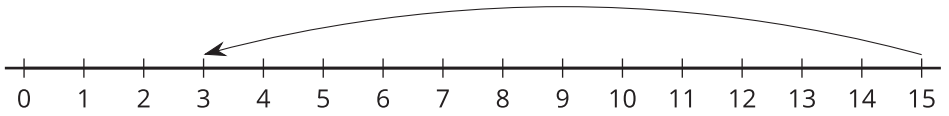

Equation:_____

4.

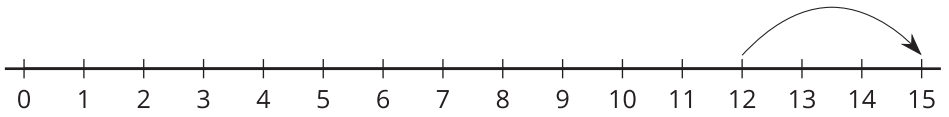

Equation:_____

5. Compare your equations with your partner.
6. Pick the 2 number lines you think are most alike. Explain your choice to your partner.