Grade 1 Unit 4
Lesson 14
CC BY 2021 Illustrative Mathematics®

Unit 4 Lesson 14: Let's Compare

WU Choral Count: Plus 10 (Warm up)

Student Task Statement

1 Which is More?

Student Task Statement

- Each partner spins a spinner.
- Each partner shows the number any way they choose.
- Compare with your partner.
- Which number is more?

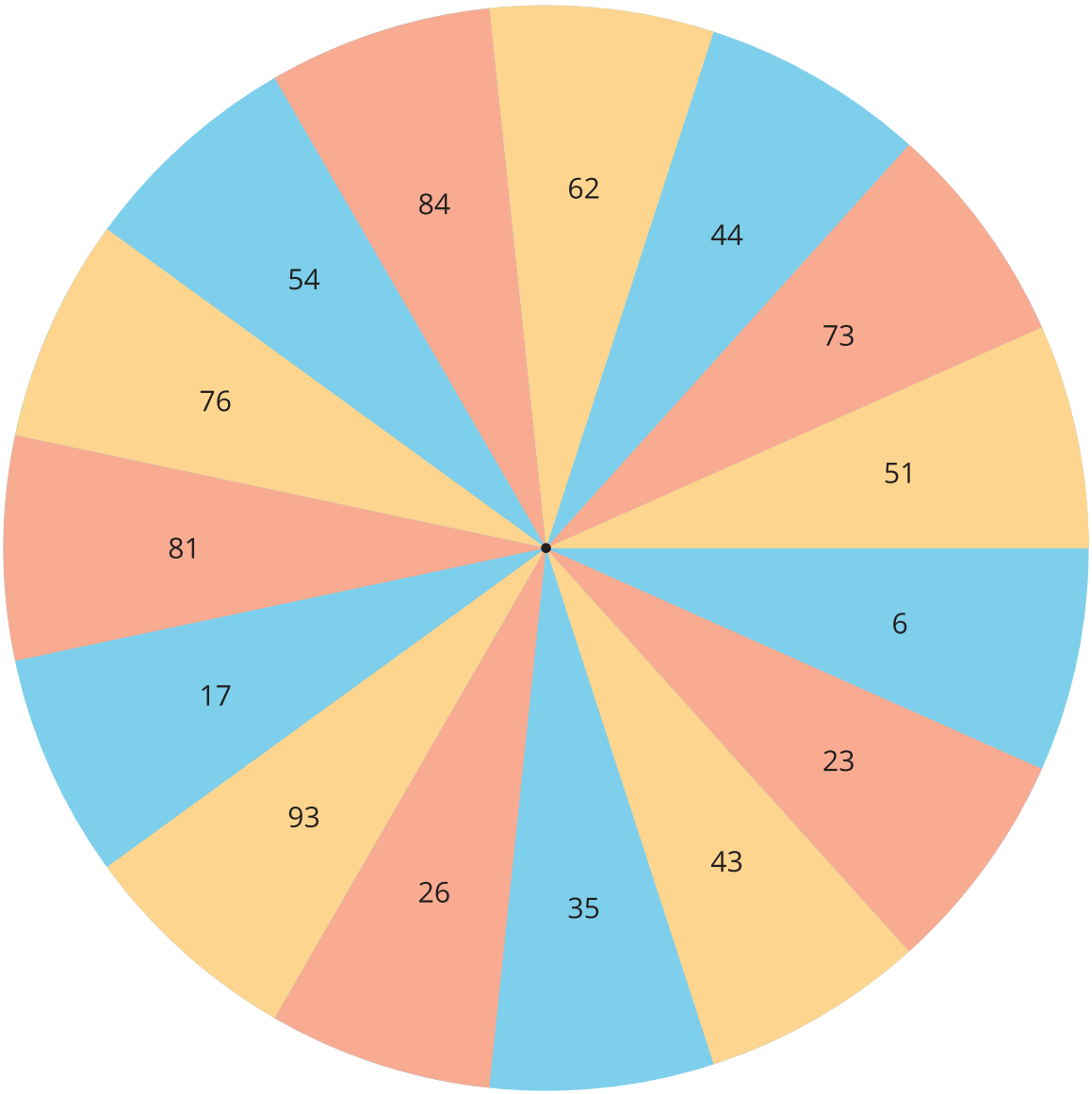

Spinner A:

Spinner B:

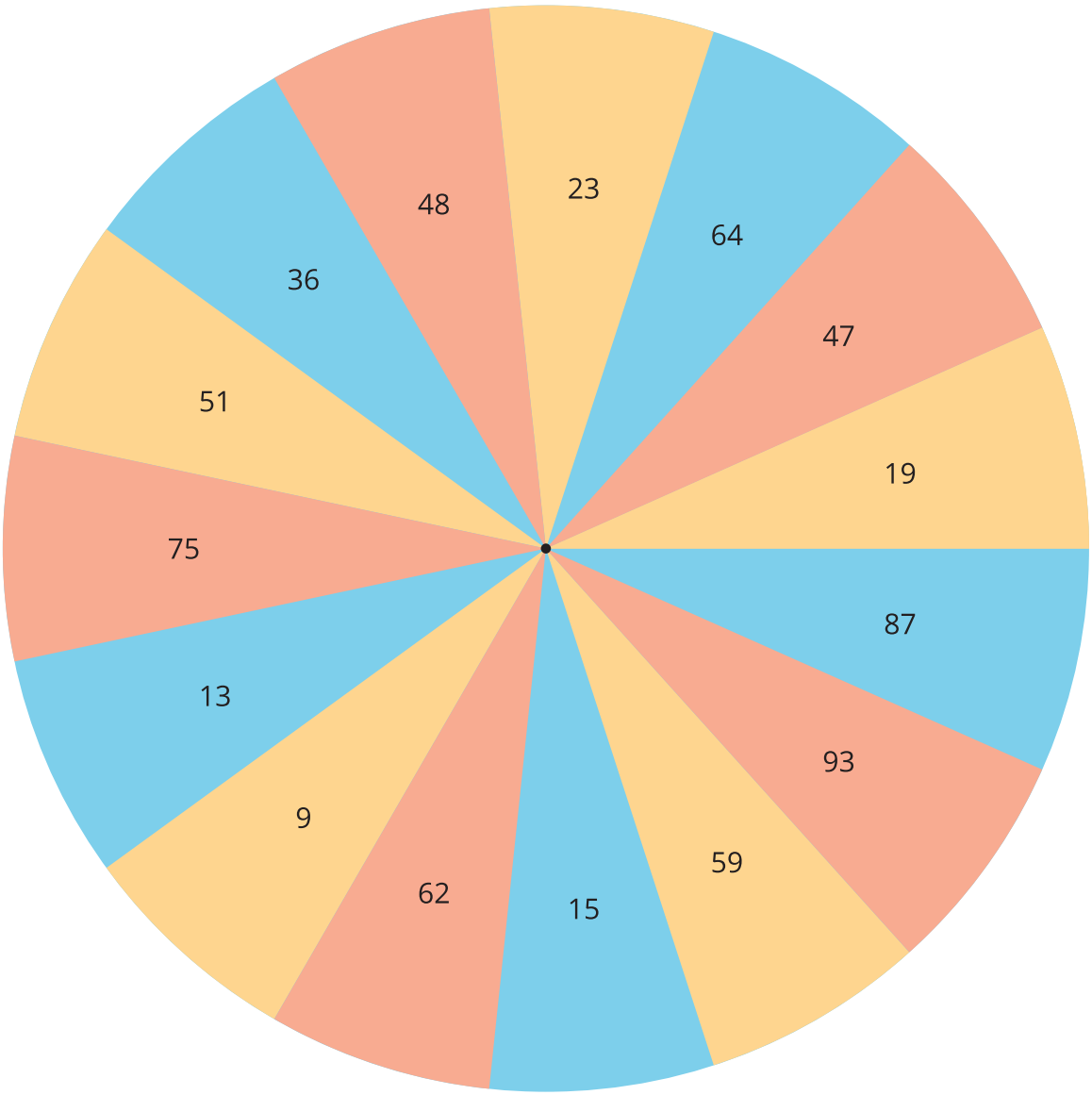

2 Elena and Noah Compare Numbers

Student Task Statement

1. Elena says 75 is greater than 65 because 7 is greater than 6.
   What do you think Elena means?
   How could Elena be more clear?

2. Noah says 39 is greater than 41 because it has a 9 and 9 is the greatest number.
   Do you agree with Noah?
   What could you tell Noah to help him compare these numbers?

3 Centers: Choice Time

Student Task Statement

Choose a center.

Write Numbers

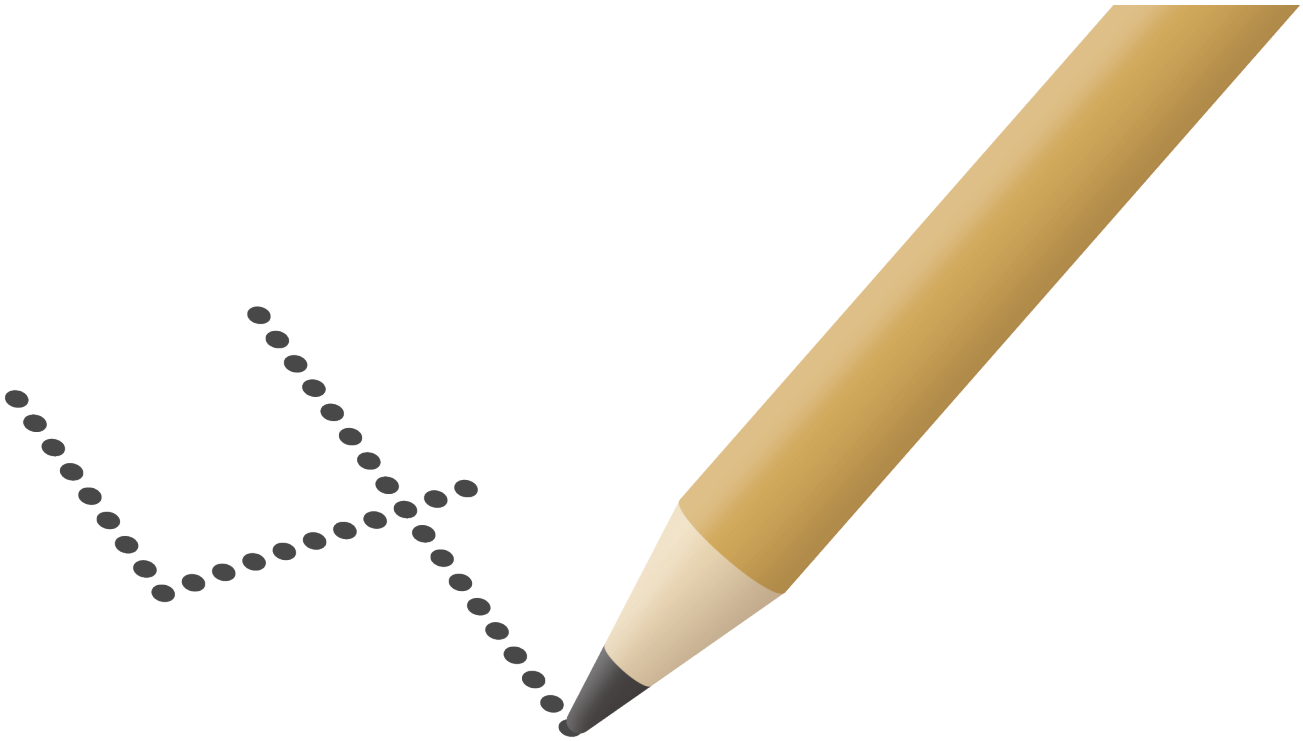

Grab and Count

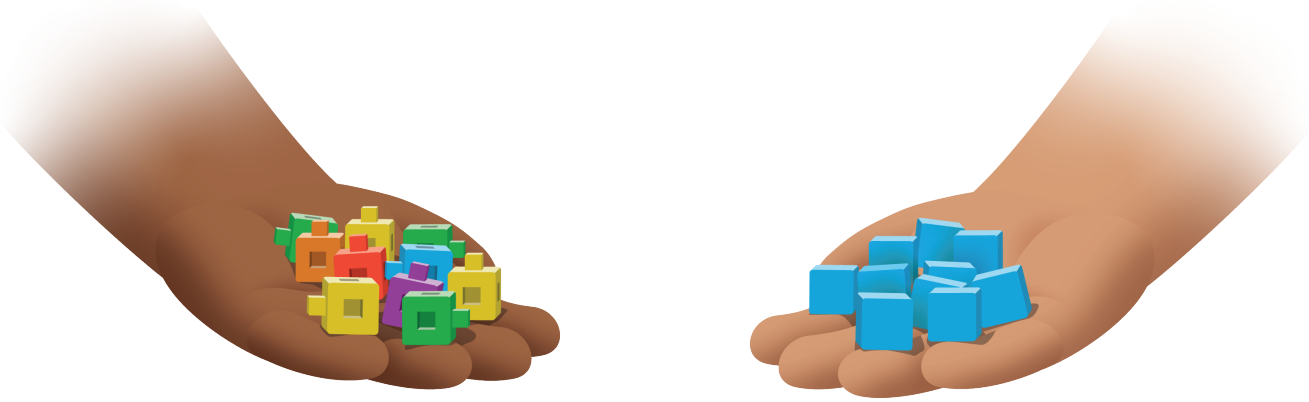

Five in a Row

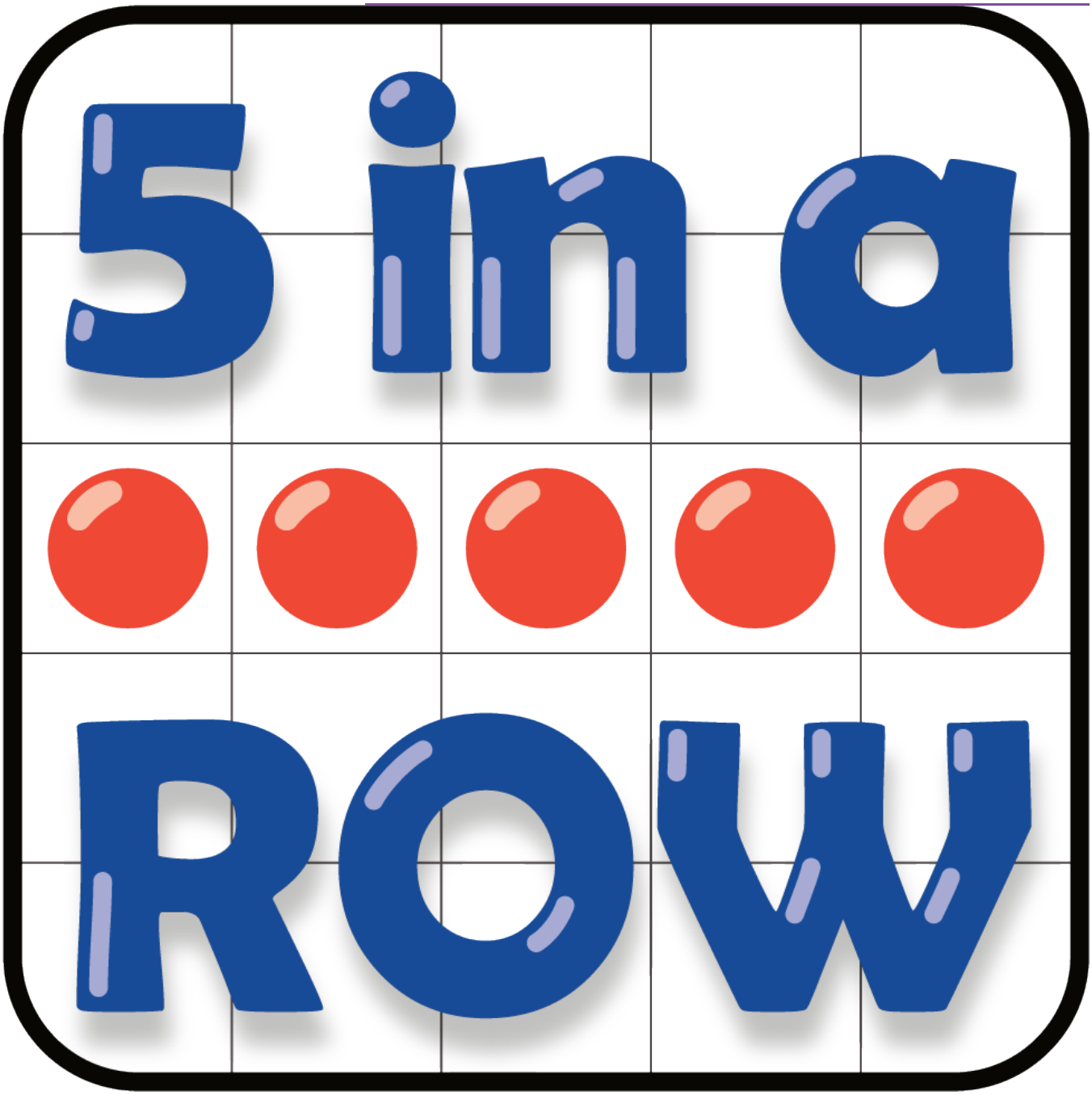
5 in a
ROW