Grade 1 Unit 6
Lesson 12
CC BY 2021 Illustrative Mathematics®

Unit 6 Lesson 12: Compare Measurements

WU Notice and Wonder: 6, 8, and 14 (Warm up)

Student Task Statement

What do you notice?
What do you wonder?

$6 + 8 = 14$

$8 + 6 = 14$

$14 - 6 = 8$

$14 - 8 = \square$

1 Friendship Bracelets

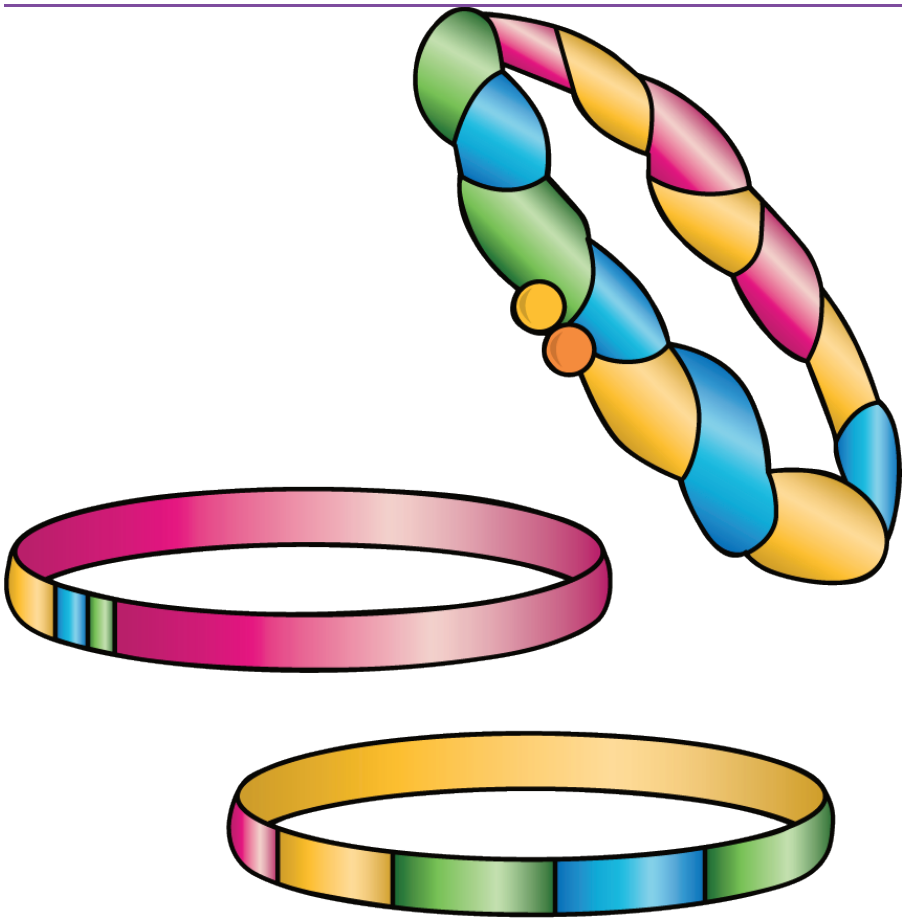

Student Task Statement

Priya and Han are comparing the lengths of their friendship bracelets.
Han's bracelet is 14 cubes long.
The length of Priya's bracelet is 4 cubes fewer than Han's bracelet.
How long is Priya's bracelet?
Show your thinking using drawings, numbers, or words.

2 Same Bracelets, Different Story

Student Task Statement

Han's bracelet is 4 cubes longer than Priya's bracelet.
Priya's bracelet is 10 cubes long.
How long is Han's bracelet?
Show your thinking using drawings, numbers, or words.

3 Introduce Write Numbers, Numbers to 120 by 1

Student Task Statement