Grade 3 Unit 8
Lesson 2
CC BY 2021 Illustrative Mathematics®

Unit 8 Lesson 2: Create Your Own Number Line

WU Which One Doesn't Belong: Fractions on Number Lines (Warm up)

Student Task Statement

Which one doesn't belong?

A

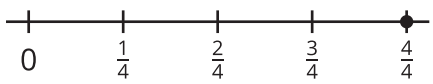

B

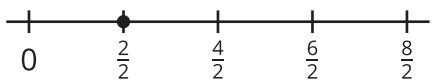

C

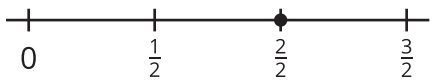

D

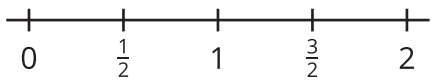

1 Create Your Own Number Line

Student Task Statement

Create a long number line on the floor.

Locate and label each fraction on the number line. Be prepared to explain your reasoning.

0	1	2	$\frac{1}{2}$	$\frac{1}{3}$	$\frac{6}{2}$	$\frac{12}{3}$	$\frac{1}{4}$	$\frac{5}{4}$
$\frac{6}{6}$	$\frac{5}{6}$	$\frac{9}{8}$	$\frac{15}{8}$	$\frac{5}{3}$	$\frac{18}{6}$	$\frac{2}{8}$		

2 Make a Statement

Student Task Statement

Write 6 fraction comparison statements about the numbers on your number line. Include 2 statements for each symbol (>, =, and <).

1.

2.
3.
4.
5.
6.

Choose 2 statements you wrote. Use numbers, pictures, or words to show that they are true.